# **Pre Board Examination 2017 – 18**

Time: 3:00 Hrs. M.M.80

**GENERAL INSTRUCTIONS:** 

- (i) This paper is consists of 3 Sections : A, B and C.
- (ii) Attempt all the questions..
- (iii) Don't write anything on the question paper.
- (iv) Read each question carefully and follow the given instructions.
- (v) All the answers must be correctly numbered and written in the answer sheet provided to you.
- (vi) Strictly adhere to the word limit given in the question-paper. Marks will be deducted for exceeding the word limit.
- (vii) Ensure that questions of each section are answered together.

Section – A (Reading – 20 Marks)

## Q.1 Read the passage given below carefully and answer the questions :

Of all the heavenly bodies the moon is the nearest to us and it is the only one that revolves round the earth. Scientists have calculated the distance of the moon from the earth. When it is nearest to the earth, it is only about 354,000 kilometres from it. When it is farthest, it is about 402,50 kilometres from it.

The moon is much smaller than the earth and it weighs much less. Scientists have also calculated the diameter of the moon; it is about 3,500 kilometres. The diameter of the earth is about 12,800 kilometres. If you could make a ball of 50 moons, you would get a ball the size of the earth. If you were to weigh a piece of the earth and a piece of the moon of the same size, you would find the earth weighing more. If the piece of the earth weighed three metric tons, the piece of the moon would weigh only two metric tons.

Scientists have studied the surface of the moon with the help of big telescopes. They have made accurate maps of the surface of the moon. These maps show mountains and valleys. The mountains on the moon are bigger than those on the earth and the valleys deeper.

The maps show us only one side of the moon for it always turns the same side to us. Scientists are trying to find out what the other side of its is like, and have in fact already taken photographs of it.

When the wind and rain beat on the rocks on the earth, their surfaces get smoother and smoother. But on the moon there is no air, no clouds, no rain and no water. So no object is ever displaced and the rough edges of the rocks and the stones on the moon would continue to be rough for ever. Besides, no object moves on the moon, and if you left a feather or a rock on the moon, it would be there for ever.

Scientists have calculated the strength of the earth pull and the moon pull and found that the earth pull is six times as strong as the moon pull. So if you could jump to a height of a metre and a half on the earth, you would be able to jump to a height of nine metres on the moon. An object weighing six metric tons on the earth would weigh only one metric ton on the moon.

The moon takes about two fortnights to revolve round the earth and it takes the same time to spin round once. So two fortnights make a day and a night on the moon.

As there is no water and no air on the moon, there can't be any life on it. So if you were to go to the moon, you should take your food, water and air with you.

## I Answer the following Questions :

 $8 \times 1 = 8$ 

- (i) What is the distance of the moon from the earth when it is nearest to the earth?
- (ii) What is the diameter of the moon?
- (iii) What is the diameter of the earth?
- (iv) What enables the scientists to study the surface of the moon?
- (v) Compare the mountains and valleys found on the moon with those found on the earth.
- (vi) Why are rocks and stones on the moon always rough?
- (vii) How much time does the moon take to revolve round the earth?
- (viii) Why does any life not exist on the moon?

II Find words from the passage which are opposite in meaning to the following:

- (i) rough (ii) pulls
- (iii) smaller
- (iv) life

Q.2 Read the passage carefully:

12

 $4 \times 1 = 4$ 

- 1. I was shopping in my home town, when I heard a young voice boom from across the aisle, "Mum, come here, there's a lady my size." The mortified mother rushed to the boy who looked about seven; then she turned to me to apologise. I smiled and told her, "It's okay." Then I looked at her wide-eyed son. He studied me from head to toe and asked, "Why are you so little?" "It's the way God made me. Some people are little. Some are tall. I'm just not going to grow any bigger." After about five minutes of questioning he returned to his mother. My life as a little person is filled with stories like that. I enjoy talking to children and explaining why I look different from their parents. It has taken many years of developing my confidence to be able to do that. It takes only one glance to see my uniqueness. I stand three feet nine inches tall. I am an achondroplasia dwarf, which is a person having very short limbs. When I was born, my mother was told I was a dwarf. Not knowing a lot about dwarfism my mum's main concern was my health. Our family doctor put her mind at ease when he told her that I would not have any major medical concerns. He was right.
- When I was growing up, my parents encouraged me to do all the things the kids around me did. So when my neighbours got two-wheel bicycles, I got a two-wheel bicycle. When they roller-skated, I roller-skated. Our neighbours treated me as a normal person. I didn't realize how short I was until I started school. There a few kids picked on me calling me names. After that I began to hate the first day of school each year. I didn't know who was new and would stare as I struggled to climb up the school-bus stairs. Some of the kids would point out and say, "Look at that kid. Look at her". Boys could be especially mean.
- 3. As time went on I tried to smile and accept the fact that I was going to be noticed all my life. 'I was determined to make my uniqueness an advantage rather than a disadvantage. My friends became increasingly, protective! What I lacked in height I made up for in personality. I had the ability to laugh, even at myself. I am 47 now, and stares have not diminished, as I've grown older. People ask my friends if I live in a doll house. They look in disbelief when they see me get out of my car on the drivers's side. During those times I try to keep a good attitude. When people are rude I remind myself, "Look what else I have a great family, nice friends." Children's questions make my life special. "Why are you so short" How old are you? Are you a mummy?" When I talk to children they leave content that their questions have been answered. My hope is that in taking time with them I will encourage them to accept their peers, whatever size and shape they come in, and treat them with respect.

### I Answer the following Questions:

4×2=8

- (i) Why did the child's mother apologie to the narrator?
- (ii) How did the narrator respond to the child's question "why are you so little?"
- (iii) How did the narrator's parents encourage her in her childhood?
- (iv) What message does the narrator want to convey to her readers through this passage?

### II Find words from the passage, similar in meaning to the following:

4×1=4

- (i) hurt, humiliated (para 1)
- (ii) the quality of being only one of a particular kind (para1)
- (iii) inspired with confidence (para3)
- (iv) persons of same age (para3)

#### Section – B (Writing & Grammar – 30 Marks)

Q.3 You are the principal of St. Albans Public School, Vikaspuri, New Delhi. From the new session the school will, as per its rules, hire buses for pick and drop of the school's students. Write a letter to M/S Chauhan Bus Services enquiring about the availability and the rates for hiring the buses.

You are Ravi, a frequent traveler. You are upset by the travel agencies inspite of charging hefty amount, they promise more than they are able to fulfill. Write a letter to the editor of a news paper on how a tourist should decide on the places of interest he wants to visit and the facilities he expects.

## Q.4 Write a story in 200-250 words on the basis of the given outline :

said that (d) ----- the train.

An old lady becomes blind-calls in doctor-agrees to pay if cured-but nothing if not cured-doctor visits daily-covets lady's furniture-delays the cure-finally cures her-doctor demands his fees-lady refuses-matter goes to court-lady says she cannot see all her furniture-matter is heard-judge gives verdict in her favour.

10

Q.5 The following passage has not been edited. There is one error in each line. Write the incorrect word and the correction against the correct blanks. The first one has been done as an example:

		_				
	example:					8×½=4
				Error	Correction	
	The passeng	er were waiting at the	e.g.	passenger	passengers	
	Station when	five policemen rushing	(a)			
	into difference	e compartments of the	(b)			
	train. After so	metimes one of them	(c)			
	comes out wi	th two young men	(d)			
	and soon the	other policemen joined her	(e)			
	The men which	ch had been arrested	(f)			
	was been cau	ught for a theft	(g)			
	They had ste	aled two cars and a motorcyc	le(h)			
<b>Q.6</b>	Fill in the bla	anks (Only One word) :				8×½=4
	It is frightenin	g to get stuck in a storm. A du	ust storr	n (a)	prove to be quite l	olinding (b)
	dangerous	s. People should take shelter (	c)	a sat	fe place. Children (	d) be
	told by (e)	parents what th	ney sho	uld (f)	in such situati	on. Some dust
	storms (g)	travel more (h)		75 mph.		
<b>Q.7</b>	Read the foll	lowing conversation betwee	n Apoc	orv and Anurag	:	4×1=4
	Apoorv:	Hello Anurag! Do you know	that the	school trip to Lu	ıcknow has been c	ancelled?
	Anurag:	No, I didn't know that. Why I	nas the	trip been cancel	led?	
	Apoorv:	Our school Principal is a little	e worrie	ed about our safe	ety.	
	Anurag:	Why is she worried?			•	
	Apoorv:	It has been raining heavily d	luring th	ne past four weel	ks. Our Principal fe	els that a landslide
	•	could occure in that area.	J	•	·	
	Anurag:	We can be safe if we take th	ne train.			
	Apoorv met Anurag and asked (a) cancelled. Anurag wanted to know why the trip h				w why the trip had	
	been cancelled. Apoorv told him that (b), Anurag asked why she was worried. Apo			•		
		and their Prin			•	•
	. ,		•			9

#### Section - C

### (Literature: Textbook & Long Reading Text – 30 Marks)

### Q.8 Read the extract given below and answer the Questions:

 $4 \times 1 = 4$ 

The voice of my education said to me he must be killed

- (i) Who speaks the above lines?
- (ii) Who is 'He' referred to?
- (iii) Why must 'He' be killed?
- (iv) What is the voice of my education?

OR

O mighty Caesar! Dost thou lie so low?

- (i) Who speaks the above lines?
- (ii) Bring out the irony in the line.
- (iii) What has happened to Caesar?
- (iv) Name the play and the playwright.

## Q.9 Answer any four of the following Questions in 30-40words each:

4×2=8

- (i) What was the aim of the game, 'Dragonguest'? Why was it disastrous?
- (ii) Brutus allows Antony to speak in Caesar's funeral but Cassis was against it. Comment.
- (iii) Why does the poet feel honoured by the presence of the snake?
- (iv) How do the words 'Look on my works, Ye mighty, and despair prove to be ironical?
- (v) What kind of practice did Patol Babu do for his role in the film?

#### Q.10 Answer any one of the following Questions in 100-120 words:

8

How did Sebastian's memory stored in disk end up on Michael's Computer. How had Sebastian entered the game?

OR

Discuss the glowing tributes Antony paid to Caesar in his funeral speech.

### Q.11 Answer any One of the following Questions in 200-250 words:

10

How was Ms. Sullivan able to influence the nature of Helen Keller?

OR

What difficulties did Helen face while studying her lessons?

# Pre Board Examination 2017 – 18

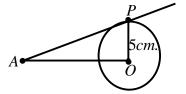
Time: 3:00 Hrs. M.M.80

#### General Instructions:

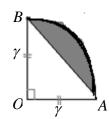
- 1. All questions are compulsory.
- 2. The question paper consists of 30 questions divided into four sections A, B, C and D.
- 3. (iii)Section A contains 6 questions of 1 mark each. Section B contains 6 questions of 2 marks each. Section C contains 10 questions of 3 marks each. Section D contains 8 questions of 4 marks each.
- 4. There is no overall choice. However, an internal choice has been provided in four questions of 3 marks each and three questions of 4 marks each. You have to attempt only one of the alternatives in all such questions.
- 5. Use of calculators is not permitted.

#### Section - A

- Q.1 If  $p(x) = 9x^2 + bx + c$  has (x+1) as a factor then show that 9+c=b.
- Q.2 Find the distance AB if A(-3,7) and B(3,-1).
- Q.3 In the given diagram find AP if AP is tangent and OP = 5cm, OA = 8cm.



Q.4 Evaluate the shaded Area given in diagram. Here  $\gamma=10cm$ . (A quadrant is here OAB.) Use  $\pi=3.14$ .



- Q.5 Evaluate the volume of cylinder having diameter = 12cm.and height = 35cm.
- Q.6 Evaluate the probability of getting 7 in a single throw of a dice.

#### Section - B

- O.7 Find the HCF OF 324 and 1008. Also find their LCM.
- Q.8 Solve the equations for x and y. 2x+3y=13 and 3x-4y=-6.
- Q.9 Find the 100<sup>th</sup> term of the AP 7,11,15,19......
- Q.10 Find the ratio in which point p(x,2) divides the line segment joining A(-3,-3) and B(5,7).
- Q.11 A cone of h=20cm. and radius = 5cm. is melted and recast into a solid sphere. Find the diameter of sphere.
- Q.12 Calculate the mode of the following data:

Marks	0-20	20-40	40-60	60-80	80-100
No. of Students	8	10	12	6	3

Section - C

Q.13 Find the values of a and b the which the following system of linear equations has infinite number of solutions 2x-3y=7 and (a+b)x-(a+b-3)y=4a+b.

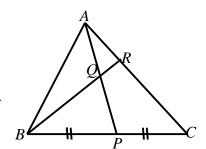
- Q.14 Using quadratic formula solve the following quadratic equations  $13x^2 + 9(x+1) (2x+3)(x+2) = 6$ .
- Q.15 If the first and last terms of an AP are 8 and 350, respectively. If its common difference is 9, how many terms are there and what is their sum?

OR

In AP: 5,9,13----- x. The sum of all these terms is 560. Find value of x. Here x is the last term.

Q.16 In the given figure, P is midpoint of BC. Q is midpoint of AP.

If BQ when produced meets AC at R, prove that  $AR = \frac{1}{3}AC$ ..



Q.17 Evaluate:  $\frac{5\sin^2 30 + \cos^2 45 + 4\tan^2 60^{\circ}}{2\sin 30^{\circ}\cos 60^{\circ} + \tan 45^{\circ}}$ 

OR

if  $\sin \theta + \cos \theta = \sqrt{2}$ , then evaluate:  $\tan \theta + \cot \theta$ 

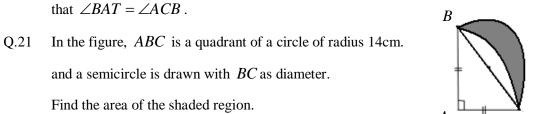
Q.18 Prove that 
$$\left(\frac{1+\sin\theta-\cos\theta}{1+\sin\theta+\cos\theta}\right)^2 = \frac{1-\cos\theta}{1+\cos\theta}$$
. **OR**  $\frac{\sin\theta+\cos\theta}{\sin\theta-\cos\theta} + \frac{\sin\theta-\cos\theta}{\sin\theta+\cos\theta} = \frac{2}{\sin^2\theta-\cos^2\theta}$ .

Q.19 Show that the points (7,10) (-2,5) and (3,-4) are the vertices of an isosceles right angled triangle.

OR

The co-ordinates of the midpoint of the line joining the points (3 p, 4) and (-2, 2q) are (5, p). Find the values of p and q.

Q.20 If AB is a chord of a circle with centre O. AOC is diameter. AT is the tangent at A as shown in figure. Prove that  $\angle BAT = \angle ACB$ .



Q.22 Two dice are thrown simultaneously and the sum of number on them is obtained. Find the probability that the sum is (a) 8 (b) multiple of 4 (c) more than 9.

Section - D

- Q.23 Find the greatest number that will divide 445, 572 and 699 leaving remainders 4, 5 and 6 respectively.
- Q.24 Divide  $p(x) = 3x^5 2x^4 + x^2 2$  by  $q(x) = x^2 + x + 1$  and check your answer by division Algorithm.

Q.25 Solve the following for  $x : \frac{1}{2a} + \frac{1}{b} + \frac{1}{2x} = \frac{1}{2a + b + 2x}$ .

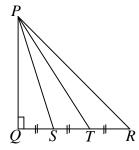
OR

Rupees 9,000 were equally divided among a certain number of students. Had there been 20 more students, each would have got 1 160 les. Find the original number of students.

Q.26 In an equilateral triangle ABC, D is a point on side BC such that 3BD=BC. Prove that 9AD<sup>2</sup>=7AB<sup>2</sup>.

OR

In given figure  $\angle Q = 90^{\circ}$  and QS = ST = TR. Prove that  $8PT^2 = 3PR^2 + 5PS^2$ .



- Q.27 From the top of a tower 60m. high, the angles of depression of the top and bottom of a vertical lamp post are found to be 30° and 60°. Find (a) The horizontal distance between the tower and the lamp post (b) The height of lamp post.
- Q.28 A bucket open at the top is in the form of a frustum of a cone. The diameters of its upper and lower circular ends are 40cm. and 20cm. respectively. If its volume is 17600 cm<sup>3</sup>. Find its total outer surface area.  $\left(\pi = \frac{22}{7}\right)$

OR

Water flows out through a circular pipe whose internal radius is 1cm. at the rate of 80cm. / sec. into an empty empty cylindrical tank, the radius of whose base is 40cm. By how much will the level of water rise in the tank in half an hour?

- Q.29 Draw a right triangle in which the sides containing the right angle are 5cm. and 4cm. Construct a similar triangle whose sides are  $\frac{5}{3}$  times the sides of the above triangle.
- Q.30 Find the median for the following data:

Wages	No. of Workers
More than 150	Nil
More than 140	12
More than 130	27
More than 120	60
More than 110	105
More than 100	124
More than 90	141
More than 80	150

Roll No.

# **Pre Board Examination 2017 – 18**

Time: 3:00 Hrs. M.M.80

#### **GENERAL INSTRUCTIONS:**

- (i) The Question paper comprises of two Sections A and B. You are to attempt both the sections separately.
- (ii) All questions are compulsory. However an internal choice is provided in two questions of **Three**Marks each & One question of **Five Marks**.
- (iii) Question No. 1 to 2 are **One Mark** questions in Section A. They are to be answered in One word or in One sentence.

	<ul> <li>(iv) Question No. 3 to 5 are Two Marks questions. They are to be answered in about 30 words each.</li> <li>(v) Question No. 6 to 15 are Three Marks questions including a value based question. Answered in about 50 words each.</li> <li>(vi) Question No. 16 to 21 are Five Marks questions. Answered in about 70 words each.</li> <li>(vii) Question No. 22 to 27 are practical based questions and each question carries Two Marks.</li> </ul>	
	Section – A	
Q.1	Indentify the functional group in the following compounds:	1
	(i) $CH_3COCH_3$ (ii) $HCOOH$	
Q.2	In the following food chain, 100J of energy is available to the lion. How much energy was available to the producer.  Plants—— Deer —— Lion	1
Q.3	A brown substance 'X' on heating in air forms a substance 'Y'. When hydrogen gas is passed over heated 'Y', it again changes back into 'X'.  (i) Name the substance (ii) Name the type of chemical reactions occurring during both the changes.	2
Q.4	<ul> <li>Explain the following statements –</li> <li>(i) At ordinary temperature the surface of metals such as magnesium, aluminium, Zinc etc. covered with a thin layer. What is the composition of this layer? State its importance.</li> <li>(ii) Some alkali metals can be cut with a knife.</li> </ul>	2
Q.5	If the image formed by a lens for all positions of an object placed in front of it is always erect & diminished, what is the nature of this lens? Draw a ray diagram to justify your answer.	2
Q.6	A compound 'A' is used in fire extinguishers, as an antacid & its small amount is also used in making bakery items. Identify the compound & also explain the reason for above mentioned us of the compound 'A'.	ses 3
Q.7	An element X (atomic No. 11) reacts with an element Y (atomic No. 17) to form a monovalent halide.	3
	(i) Identify the position of X & Y in group & period in the periodic table.	-
	(ii) State whether these elements are metal or non-metal?	
	(iii) Describe nature of oxide of element X.	

Q.8	Name	the following:	3	
	(i)	The three carbon molecule that is formed due to break down of glucose during respiration	on.	
	(ii)	The nitrogeneous waste that is removed from the blood in our kidneys.		
	(iii)	How do unicellular organisms generally remove waste?		
Q.9	Expla	in how the movement of leaves of a sensitive plant different from movement of shoots		
	towar	ds light?	3	
Q.10		are fossils? List two methods by which the age of fossils are determined?	3	
Q.11		are many common people who fought for protecting the environment such as Sunder La	al	
		guna, who started Chipko movement to protect trees.	3	
	(i)	Do these kinds of movements inspire you? Give your answer with reason.		
	(ii)	As the population is increasing our demands are also increasing. How can we conserve	<b>!</b>	
	/····\	forests and yet meet our demands?		
0.40	(iii)	What values does Chipko Movement invoke?		
Q.12		the cause of dispersion of white light by a glass prism. How did Newton, using 2 identical		
	_	prisms, show that white light is made of 7 colours? Draw a ray diagram to show the path		
		w beam of white light, through a combination of two identical prisms arranged together in		
	mvert	ed position with respect to each other, when the first prism of the combination.  OR	3	
	(i)	What will be the colour of sun when it is observed from a place on the earth (a) early in		
	(1)	morning (b) at the noon? State the reason for the change in colour observed.		
	(ii)	The sky appears dark instead of blue to an astronaut. State its reason.		
	()	and any approximations of the contract of the		
Q.13		resistors of $5\Omega$ , $10\Omega$ and $15\Omega$ are connected in series and the combination isconnected	to	
battery of 30V. Ammeter and Voltmeter are connected in the circuit. Draw a circuit diagra				
		ect all the devices in proper correct order. What is the current flowing and potential	3	
difference across $10\Omega$ resistance?				
Q.14	(i)	Out of an AC generator and DC generator which one uses a (a) split rings (b) slip rings.		
	(ii)	What type of generator is used at power stations?		
0.45	(iii)	Name the phenomenon which is made use of in an electric generator?	3	
Q.15		ny 3 advantages of using solar cooker for cooking instead of fossil fuels.	3	
Q.16	(i)	What is meant by 'refining of metals'? Draw neat and labeled diagram of electrolytic		
	/;;\	refining of copper.  Explain how the properties of an alloy are different from these of constituent metals?	5	
Q.17	(ii)		_	
Q.17	(i) (ii)	Soaps and detergents both are same type of salts. State the difference between the two Describe in brief the cleansing action of soap.	).	
	(ii) (iii)	Why do soaps not form lather (foam) in hard water?		
	(iv)	Why is excessive use of detergents discouraged? Give two reason.	5	
Q.18	(i)	Draw a neat diagram of an excretory unit of a human kidney and label the following part		
Q. 10	(1)	(a) Bowman's capsule (b) Renal artery (c) Glomerulus (d) Collecting duct	.0	
	(ii)	Give one advantage of having a large number of these highly coiled structure in our		
	(,	kidney.	5	
			-	

Q.19 (i) For pollination to take palace, pollen grains need to be transferred to the stigma. 5 (a) Which part of the flower produces the pollen grains? (b) Give the property of stigma due to which it receives the pollen grains. (c) Pollen grain transfer can be to the stigma of the same flower or to that of a different flower. Name the type of pollination of these flowers. (ii) Draw a labelled diagram of a flower? OR (i) State the reasons for the following: (a) Testis in human males are located outside, the body. (b) Changes are seen in boys and girls at the time of puberty. (c) People adopt contraceptive methods. (ii) Explain the following terms in brief – Implantation and menstruation. Q.20 (i) Define focal length of a spherical lens. (ii) A divergent lens has a focal length of 30cm. At what distance should an object of height 5cm. from the optical centre of the lens be placed so that its image is formed 15cm. away from the lens? Find the size of the image also. (iii) Draw a ray diagram to show the formation of image in the above situation. 5 Q.21 (i) Show different ways in which three resistors of r ohm each may be connected in a circuit. In which case is the equivalent resistance of the combination: maximum and minimum. (ii) What would be the reading of ammeter and voltmeter in the given circuit. 5 Section - B Q.22 A strip of copper was placed in a beaker containing zinc sulphate solution. On observing the strip next day, was there any colour change in the strip. 2 Q.23 A teacher warned the students to take some precaution while using acetic acid in laboratory for 2 an experiment to study its properties. Mention any two precaution. Q.24 A student is observing a permanent slide showing sequentially the different stages of asexual reproduction taking place in yeast. Name this process and draw diagrams, of what he observes, in a proper sequence. 2 Q.25 Why is some KOH placed in a small test tube in the flask with germinating seeds in the 2 experiment to demonstrate occurrence of respiration in germinating seeds? Q.26 When a (60W. 220V) bulb and a (100W, 220V) bulb are connected in a series, then which bulb will grow brighter? 2 Q.27 A student has focused the magnified image of a candle flame on the screen using a convex lens. How he gradually moves the candle flame towards the lens and each time focuses the image on the screen. (i) In which direction – towards or away from the lens, does he move the screen each time to focus the flame? (ii) What happen to the size of Image – does it increase or decrease?

\*\*\*\*\*

Roll No.	
----------	--

# **Pre Board Examination 2017 – 18**

Time: 3:00 Hrs. M.M.80

- . General Instructions:
- i. The question paper has 27 questions in all. All questions are compulsory.
- ii. Marks are indicated against each question.
- iii. Questions from serial number 1 to 7 are very short answer type questions. Each question carries one mark.
- iv. Questions from serial number 8 to 18 are 3 marks questions. Answer of these questions should not exceed 80 words each.
- v. Questions from serial number 19 to 25 are 5 marks questions. Answer of these questions should not exceed 100 words each.
- vi. Question numbers 26 & 27 are map questions from History with 1 mark each.
- vii. Question number 28 is map question of 3 marks from Geography.
- viii. For Q. Nos. 26, 27 and 28 (map based questions) one outline political map of India is provided. After completion the work, attach the map inside your answer book.
- ix. Questions at Serial Number 20, 22, 24 & 25 have Internal Choice. Attempt any one option out of the given in each of these questions.

Q.1	Who wrote the book "The Bitter cry of outcast London"?	1
Q.2	Who was the founder of "Hoa Hao Movement"?	1
Q.3	Name the viceroy who announced a vague offer of dominion status for India in Oct. 1929?	1
Q.4	Name the 2 <sup>nd</sup> most important cereal crop grown in India?	1
Q.5	Which state in India has the maximum number of recognized regional or state parties?	1
Q.6	What was the Civil Right Movement in United States?	1
Q.7	How can democratic Reforms carried out?	1
Q.8	"Presidency Cities followed the racial pattern" Prove this statement citing examples fro	n
	Bombay.	3
Q.9	Mention any three proposals with reference to the Non-cooperation Movement as suggest	ed
	by Gandhiji?	3
Q.10	Name three major iron-ore belts of India. Mention their characteristics.	3
Q.11	Why are multi purpose projects called "the temples of Modem India"?	3
Q.12	Why political parties are essential for Modern democracies? Explain any three reasons.	3
Q.13	Examine the political outcome of Democracy.	3
Q.14	Examine the significance of Decentralization.	3
Q.15	"We have different identities in different context" support the statement with three factor?	3
Q.16	Why is the tertiary sector becoming more important in Recent times?	3
Q.17	What steps have been taken by the Govt. to improve credit facilities in the rural areas?	3
Q.18	Which rights were given to the consumer according to COPRA?	3

Q.19	How did nationalism in Vietnam emerge through the efforts of different sections of the soc	ciety
	to fight against the French? Explain.	5
Q.20	How did print culture affect women in the 19th century India?	5
Q.21	"The International trade of a country is considered as its economic barometer"	
	collaborate the statement giving proper examples.	5
Q.22	"Indiscriminate use of resources has led to numerous problems" justify. How can this	3
	situation be averted?	5
	OR	
	How much land is degrades in India at present? How is land an important resource? Men	tion
	the relief feature if India and their importance.	
Q.23	Describe any three demands of the Sri Lankan Tamils. How did they struggle for their	
	demands?	5
Q.24	Do you think Globalisation as fair Globalisation? How can we achieve fair Globalisation?	5
	OR	
	Discuss the function of WTO?	
Q.25	What are the limitations in the use of per capita income as an Index of economic	
	development?	5
	OR	
	How is HDI calculated? What are its components? Which organisitation conducts HDI?	
Q.26	On the outline map of India mark. Lahore	1
Q.27	On the outline map of India, locate & label the place associated with the cotton mill worker	er
	satyagraha.	1
Q.28	On the outline map of India mark. (i) Golden Quadrilateral (ii) Haldia Port (iii) Major rice producing states	3

2

Roll No.

# **Pre Board Examination 2017 – 18**

Time: 3:00 Hrs. M.M.80

I kekU; funkk

bl itu i = ea pkj [k.M gS d] [k] x] ?k A pkjks [k.Mks ds ituka ds mRrj nsuk  $\vee$ fuok; l gSA

; Fkkl EHko iR; td [k.M ds i/ uka ds mRrj क्रमशः fnft, A

[k.M & d

# lk1 fuEu xa k"k dksi<ej i i ukadsmRrj nlft, A

pkyhłdh vf/kdkik fQYeaHkkik dk bLreky ugh djrh] blfy, mllgaT; knk lsT; knk ekuoh; gksuk iMkA lokØ fp=iV ij dblcMs& cMsdkkeM; u gq gå ysdu ospsiyu dh lkoMkksEkdrk rd D; kaugha i gyp ik, bldh [kkst ckdh gå pkyhł dk fpj & ; opk gksuk ; k cPpka TkJ k fn [kuk , d fo"kskrk rk] g\$ gh] lcls cMs fo"kskrk "kk; n ; g g\$fd osfd lh Hkh l stdfr dksfonskh ugh yxrsh

psiyu Bes Isbgeb cu tkrsgs; g I tiko gSfd din vFkktebbcLVj dhVub pkyhlpsiyu IscM+ gkL; & ifrikk gksfdUrqpsiyu dh rjg ekuoh; I osnuk IsifjiwklughA

, d gksyh ds R; ktigkj dks NkM+ns arks Hkkjrh; ijEijk ea 0; fDr ds vius ij gilulik Lo; a dks tkurs & cu⊳rs gkL; kLin cuk Mkyus dh ijEijk ughads cjkcj g\$\land Xkkpkavkti yksd laldfr earc Hkh og "kk; n gkli uxj l H; rk earks og Fkh ugha p\$lyu dk Hkkjr ea egRo; g g\$fd og Bvxstka tis 0; fdr; kaij giluadk volj nsrsgål pkyhl Lo; a ij l cls T; knk rc gilrk g\$tc og Lo; a dks xokber] vkRefo"oklh] l Qy] "kfDr"kkyh JsBfn[kykrsgål

- 1- dk\(\mathbb{e}\sM\); u dk \(\nabla Fk\)Z crkb, A 1
- 2- pkyhldh fQYeads h gkrh gA 1
- 3- pkyhldh fo″kskrki, crkb, A 2
- 4- Hkkjr eagksyh dk R; kSgkj D; kaifl) g& 2
- 5- PkkyhZLo; aij de qil rs q**a**

# lk2 fuEu ima; K'k dksi<elj i žukadsmRrj nlft, A

igys Is d**(**N fy [kk HkkX; ea eugt ughayk; k q**3** 

viuk I ([k m] us vius

Hkotcy Isghik; k g&

idfr ugha Mjdj >pdrh g&

dHkh HkkX; dscy 1 }

Ink gkjrh og eu(; ds

mn; e IsJety IA

cgek dk ∨fHky{k&

i<k djrsfu: n; eh ik.kh

/kkrsohj dq& vad Hkky dk

Ckgk Hkapka Isikuh A

HkkX; okn vkoj.k i ki dk vk\$ "kL= "kk\$k.k dk]

	ftllsj[krk nck ,d tu		
	Hkkx nuljstu dk IkuNksfdI h HkkX; oknh I }		
	; fn fof/k & vtd icy g&		
	Ikn ij D; kansch u Lo; a		
	olqkk fut jru mxy g& lpi(Nkark}"kjeagh		
	clrhgsnhfir fou; dh		
	l fa/k opu l ai√ī; ml h dk ftlea "kfDr fot; dh		
	lgu"khyrk] {kek] n; k dks		
	rHkh intrk tx g& cy dk nilpedrk ml ds		
	ihNstc txex g <b>a</b>		
	1- euq; dksl (k foll dscy ij iklr gksrk gå		1
	2- cgek dk fy[kk gy/k dkû ugh feVk l drk\		1
	3- ntkki; dksdkiu feVk I drk gsi		1
	4- HkkX; okn dscy ij D; k fd; k tk I drk g&		2
	5- dk0; kárk dk eny. I ansk D; k gs.		2
	<b>½[k.M &amp; [k½</b>	!	
i <i>1</i> 3	funškuų kjokū; ifjofrir dlft, &		3
	1- vIgk; 0; fDr dh Igk; rk djusokyk egku~gkrk g <b>&amp;</b>	ИeJИ	
	2- ge ykox unh eargusx, FkA	W a pr%	
	3- nšk dsfy, ej feVkusokyk I Ppk nšk HkDr gk <b>s</b> rk g <b>&amp;</b>	1⁄okD; dk i⊅kj crkb,½	
i <u>4</u> 4	funškluų kjokū; ifjofrit dlft, &		4
	1- falku fl <b>p</b> kblajrk g <b>%</b>	%debkP; ½	
	2- og i<+jgk gå	<b>14kkookP</b> ; ½	
	3- ∨k∨kţ [ksyk tk, A	¼ <b>dr</b> ፟፟፟፟	
	4- uko cgr rst cg jgh gAA	%okP; dk i⊅kj crkb,½	
i <b>z</b> 5	j{Wadr inkadk ifjp; nlft, &		4
	1f′k <u><b>rst</b></u> n <b>kM</b> rk g <b>%</b>		
	2- <b>xxk</b> ifo= unh g&		
	3- xq <b>vkg</b> f″k′; ppkldjjgsg <b>%</b>		
	4- os dke <b>djjgsg</b> A		
i <u>2</u> 6	i£Dr;kaeaiz,Qr jl rFkk LFkk;h Hkko crkb,&		4
	1- ,¶h "kMarjkT; djrhg§ru ij ughagn∻, ij]		
	uj dsåpsfo"oklkaij] J`)k]HkfDrizk; ijA		

2- osd: .kk dsik=(
tw>rh ekuork dslkFk
tw>usdh mæx lsosofpr g\$

- 3- fpyfpykrh /kii dks tks pknuh nios cuk] dke i Meusij tks dja "kgj dk Hkh I keukA
- 4- vnHkur jl dk, d mnkj.k fyf[k, A

[k.M & x

## iz7 fuEu xâkk''k dksi<elj i'zukadsmRrj fyf[k, &

5

fL=; kadk fd; k gqvk  $\vee$ uFkZ; fn i<kus dk gh ifj.kke g\$rksiq 'kkadk fd; k gqvk  $\vee$ uFkZHkh mudh fo|k  $\vee$ k§ f"k{kk dk gh ifj.kke le>uk pfg, A ce ds  $\times$ ksys Qcduk] uj gR; k djuk] Mkds Mkyuk] pkfj; ki djuk] ?khi ysuk & ;s lc ; fn i<us & fy[kus gh dk ifj.kke gks rks l kjs dkNyst] Ldny  $\vee$ k§ i kB"kkyk, i cn gks t kuh pkfg, A i jarq fof{klrkq ckr0; fFkrka $\vee$ k§  $\times$ gxirkads fl ok , I h nyhyaišk djus okys cgq gh de feyaxA "kdq yk us nq; ar dks dVqokD; dgdj dkSu & I h  $\vee$ LokHkkfodrk fn[kkb\Lambda D; k og ; g dgrh fd &

Bvk; Zi= "kkck"k!cMk vPNk dke fd; k tksejslkFk xkdkoZ& fookg djdseplj x, A uhfr] U; k;] I nkpkj vkj/keZdh vki iR; {k efirZqB

iRuh ij ?kkgi Is?kkgi  $\sqrt{R}$ ; kpkj djds tks ml Is, sih  $\sqrt{k}$ "kk j [krs g) os eug; LoHkko dk fdapr~Hkh Kku ugha j [krs]

- 1- i<&& fy[ksiq'k Hkh dk&u & dk&u lsnqdeZdjrsns[kstkrsgAk
- 2- nq; r dsifr "kdryk dsdVqopukadksLokHkkfod D; kacrk; k x; k q&
- 3- nq; r us "kdryk ds I kFk D; k fd; k Fkk\

# iz8 fuEufyf[kr i\*zukack mRrj fyf[k, &

 $2 \times 4 = 8$ 

- 1- fcfLeYyk [kk; I kjs thou [kmpk I s D; k ekxrsjgs mllgalakhr dk uk; d D; kadgk x; k
- 2- y {kd usd M+& djdV dk < j fdl sdgk g i v k j D; ka
- 3- ckyxkscu Hkxr dk eR; q ds I scalk ea D; k fopkj Fkk rFkk D; ka
- 4- uokc l kgc us [khjs dks [kkus; kk; fdl i dkj cuk; k\

# iz9 fuEu innz, k"k dksi<elj i tukadsmRrj fyf[k, &

y[ku dgk gfl gejstkukA lugqnb lc/kuqk lekukAA

dk Nfr ykHkqtw/kuqrkjA ns[kk jke u; u dsHkkjAA

Nıyr VIV j?kijfru nkl NA equ fcuqdkt dfjv dr jkl NA

ckSysfprSijIwdh vkjjkA jsIBIquSgItlkkm u ekjkAA

ckyd ckfy c/kkfu rkghA doy effu TkM+tkufg ekghAA

cky cgepkjh vfr dkgh A fofLo fcfnr {kf=; dy nkghAA

5

- 1- y{e.k us/kuqk dsfo'k; eaD; k dgk\
- 2- ij"kijketh us y{e.k dksfdl idkj Mjk; k\
- 3- ij"kijketh fo"o eafdl : lk eaifl ) Fkb.

## iz10 fuEufyf[kr izukadk mRrj fyf[k, &

 $2 \times 4 = 8$ 

- 1- **Btksu feyk Hay mlsdj ywHro'; oj.k**6& i fiDr eadfo us D; k l nnšk fn; k g\$. Nk; k er Nwk dfork ds ek/; e lsLi'V dhft, &
- 2- Ball; InhuBdfork eaek, uscl/h dkstkslh[k nh g] og vkt ds; og ealkh i bl fxd gSLi'V dhft, &
- 3- dfo uslærdkj dsfdl vkpj.k dksml dh euq; rk dgk gå
- 4- BQI yB dfork eafdu vko"; d rRokadh ckr dgh xb1 gA
- iz11 Hkhrjh mUesk D; k g\$ ys[kd us vius ys[ku ds fo'k; eaD; k crk; k rFkk vkReu(fkkl u dks fdl i dkj i dV fd; k \

## [k.M & ?k

iz12 fuEu ealsfdlh, dfo'k; ij fucalk fyf[k, &

10

4

1- vkrdokn %, d fo"o0; ki h l eL; k

Malkkjr eavkardokn dk bfrgkl] vkardokn dk l ek/kku] mil agkj½

2- ukih re day J)k qks

\*ilrkouk] ukjh f"k{kk dk egRo] f"kf{kr ukjh dh Hkfiedk] ukjh dh ifjokj eaHkfiedk] ukjh dk l kekftd
Lrj] mil gykj½

**3- eknd n0**; **%Ekk6 dk ) kj %** 

We knd n0; ka dk i idkj  $\vee$ k§ i i kko] e knd n0; ka ds I sou ds n(i i j. kke] e knd n0; ka ds I sou dh c<fh i pfRr] e knd n0; ka I s N(v) dkj ka ds mi k; l mi I ajkjl2

iz 13 vius {ks= eagksjgh v/kk/kk/kk/k o`{kkadh dVkbZds fo'k; eatkudkjh nsrsgq ou foHkkx ds ou vf/kdkjh dks i = fyf[k, &

∨Fkok

iołkjkg.k t\$sjkekpd; k=k ij vki tkuk pkgrsg\$firk dksbl dsfo'k; eatkudkjh nsrsgq vuæffr iklr dhft,&

ił 14 ∨kS|ksxd esysij foKkiu r\$kj dhft, &

5

5

∨Fkok

vkiusiųrdkarFkk LVskulldh ublnųdku yxkblg\$mldk, d foKkiu lekpkj i= grqr\$kj dhft,&