# Practice Set 1

A Test Based on the Whole Content of Class 2nd Science

1.

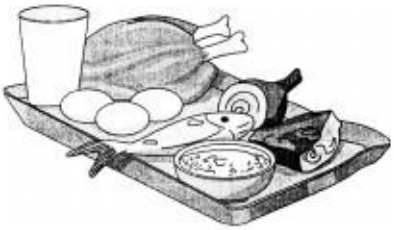

The given food items are

(a) energy giving food (b) body-building food
(c) protective food (d) roadside food

2.

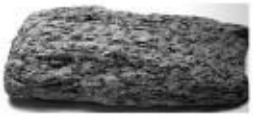

Schist is an example of

Schist

(a) metamorphic rock
(b) sedimentary rock
(c) lava rock
(d) None of the above

3. Write the name of the product that we get from the plants that are shown below.

A. 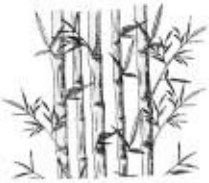 .....

Bamboo plant

B. 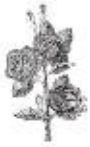 .....

Rose plant

C. 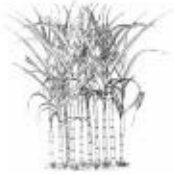 .....

Sugarcane plant

| | A | B | C |
|---|---|---|---|
| (a) | Wood | Oil | Sugar |
| (b) | Wood | Seeds | Sugar |
| (c) | Paper | Perfumes | Sugar |
| (d) | Paper | Oil | Cloves |

4. Which of the following statements is correct?
(a) It is always safe to play on the road
(b) We must use the footpath while walking
(c) When the traffic signal shows red, the vehicles should move
(d) It is not necessary to obey all the traffic rules

5. Give the one word for the following puzzle.

Who am I?

I help the leaves to rustle and pinwheel to turn.

(a) Gale (b) Storm
(c) Breeze (d) Wind

6. Which of the following yield fibre?

(a) 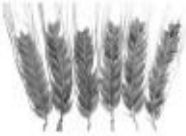

Barley

(b) 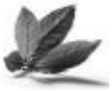

Tea

(c) 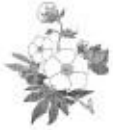

Cotton

(d) 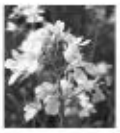

Mustard

7.

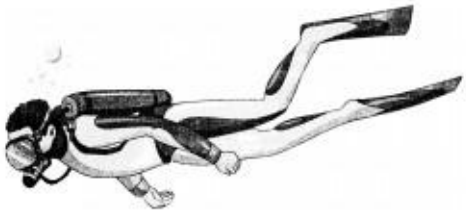

The person in the given figure is a/an

(a) doctor
(b) soldier
(c) diver
(d) astronaut

8.

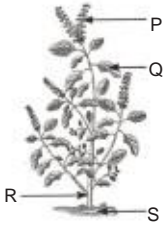

Which part of the given plant produces seeds?

(a) P (b) S
(c) Q (d) R

9.

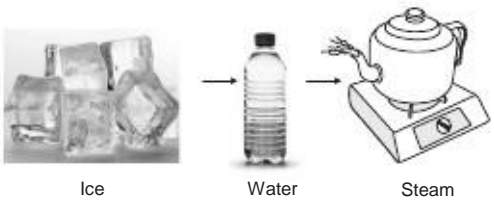

What causes water to change from one form to another?

(a) Heating
(b) Cooling
(c) Heating and cooling
(d) None of these

10. Look at the pictures given below. Match the plant with its correct type.

| Column I | Column II |
|---|---|
| A. 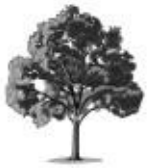 | (i) Herb |
| B. 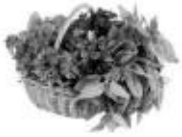 | (ii) Shrub |
| C. 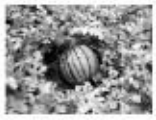 | (iii) Tree |
| D. 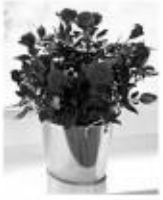 | (iv) Creeper |

Codes

| | A | B | C | D |
|---|---|---|---|---|
| (a) | (iv) | (iii) | (ii) | (i) |
| (b) | (iii) | (iv) | (ii) | (i) |
| (c) | (iii) | (i) | (iv) | (ii) |
| (d) | (iv) | (ii) | (i) | (iii) |

11. A pond contains clean water. Which of the following activities will produce least pollution of water?

(a) Washing clothes in the pond
(b) Animals bathing in the pond
(c) Washing motor vehicles in the pond
(d) Swimming in the pond

12. Which of the following is incorrectly matched?

(a) 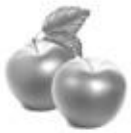 Food stored in a fruit

(b) 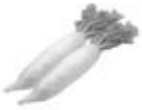 Food stored in a stem

(c) 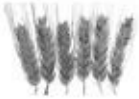 Food stored in seeds (wheat)

(d) 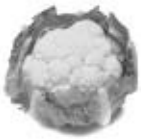 Food stored in flower

13. Which of the following tree gives us gum?

(a) Acacia tree
(b) Coconut tree
(c) Banyan tree
(d) Mango tree

14. Match the following columns.

| Column I | Column II |
|---|---|
| A. Gorilla | (i) Cave |
| B. Snake | (ii) Den |
| C. Tiger | (iii) Hole |
| D. Bear | (iv) Open places |

Codes

| | A | B | C | D |
|---|---|---|---|---|
| (a) | (iv) | (iii) | (i) | (ii) |
| (b) | (ii) | (i) | (iii) | (iv) |
| (c) | (i) | (iii) | (ii) | (iv) |
| (d) | (iv) | (iii) | (ii) | (i) |

15.

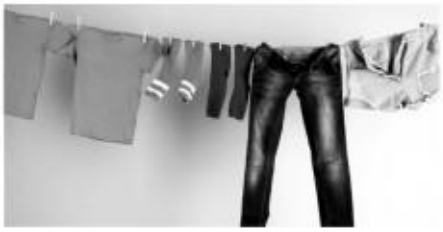

Clothes take longer time to dry on a

(a) sunny day
(b) rainy day
(c) dry day
(d) windy day