Sample Question Paper

SECTION–A

1. Which are the algorithm based on add/subtract and shift category:

(A) Restoring division
(B) Non-restoring division
(C) SRT division
(D) All of these

2. A popular method knows as double-dabble method also knows as _____:

(A) Divided-by-one method
(B) Divided-by-two method
(C) Both
(D) None of these

3. Which method is used to convert a large decimal number into its binary equivalent:

(A) Double dabble method
(B) Divided-by-two-method
(C) Both (A) and (B)
(D) None of these

4. 3 bit binary numbers can be represented by _____:

(A) Binary number
(B) Decimal number
(C) Hexadecimal number
(D) Octal number

5. The capacity of floppy disk is 1.44 MB. That means, you can store_____ (approximately) in the disk.

(A) 1.44×1024 bytes
(B) $1.44 \times 1024 \times 1024$ bytes
(C) $1.44 \times 1024 \times 1024 \times 1024$ bytes
(D) $1.44 \times 1024 \times 1024 \times 1024 \times 1024$ bytes

6. What does PCMIA stand for ?

(A) Portable Card Memory for Computers International Association
(B) Personal Computer Multimedia Card International Association
(C) Personal Computer Memory Card International Association
(D) Personal Card Memory of Computers International Association

7. Which of the following is NOT a type of SRAM?

(A) Async SRAM
(B) EDO SRAM
(C) Sync SRAM
(D) Pipeline Burst SRAM

8. _____ is both static and non-volatile.

(A) DRAM (B) RAM

(C) ROM (D) Cache

9. What is the correct HTML for making a hyperlink?

(A) ICT Trends Quiz

(B) ICT Trends Quiz

(C) <http://google.com

(D) url="http://google.com">ICT Trends Quiz

10. Choose the correct HTML tag to make a text bold?

(A) <b> (B) <bold>

(C) <bb> (D) <bld>

11. What is the correct HTML for adding a background color?

(A) <body color="yellow">

(B) <body bgcolor="yellow">

(C) <background>yellow</background>

(D) <body background="yellow">

12. What is the correct HTML tag for inserting a line break?

(A)
 (B) <lb>

(C) <break> (D) <newline>

13.

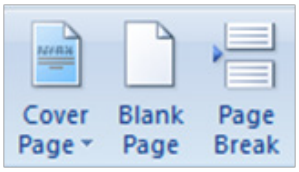

Under Which group on the ribbon do u find the given image.

(A) Font (B) Pages

(C) Style D . Paragraph

14.

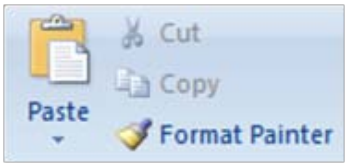

Under Which group on the ribbon do u find the given image.

(A) Clipboard (B) Editing
(C) Paragraph (D) Text

15. Pressing F8 key for three times selects

(A) a word (B) a sentence
(C) a paragraph (D) entire document

16. What does Ctrl + = key effect?

(A) Superscript (B) Subscript
(C) All Caps (D) Shadow

17. To edit a cell, you should NOT_____.

(A) Press Alt (B) Press F2
(C) Click the formula bar (D) Double click the cell

18. To select non-adjacent columns, hold down _____ key while selecting the columns.

(A) Space bar (B) Shift
(C) Atrl (D) Alt

19. To digits as same way as plain text, you should first insert a _____.

(A) Comma (,) (B) Pound sign (#)
(C) Apostrophe (‘) (D) Semicolon (;)

20. _____ is text that appears above the top margin of every page.

(A) Header
(B) Footer
(C) Heading
(D) Title

21. Slide show means viewing the slides of presentation in succession. Which one of the following master views is available in PowerPoint?

(A) Slide Master
(B) Handout Master
(C) Notes Master
(D) All of these

22. Which of the following statements is true?

Statements A: Notes pane allows you to add information or speaker notes that you want to share with the audience

Statements B: Slide sorter view is the only views that is used in PowerPoint.

(A) Statement A is correct
(B) Statement B is correct
(C) Statement A and B are correct
(D) Neither statement A nor statement B is correct

23. Match the following:

A	B
1. Transition	(A) View the look of the text on each slide.
2. Slide pane	(B) Is a type of special effects
3. Ctrl + M	(C) Allows to run presentation
4. F7	(D) Allows to add new slide
	(E) Allows to run spell check

(A) 1-B, 2-A, 3-D, 4-E
(B) 1-D, 2-C, 3-E, 4-A
(C) 1-B, 2-C, 3-D, 4-E
(D) 1-A, 2-D, 3-B, 4-E

24. Jack wants to run PowrePoint presentation using short cut key. Which one of the following short cut keys Jack should apply to run presentation?

(A) Alt + F8
(B) F5
(C) F7
(D) F1

25. To limit the number of records that appear in a report, you must:

(A) set the Limit option in Layout view
(B) set Page Layout options
(C) delete records from your tables
(D) set the Return option in the query design

26. Microsoft Access 2007 is a:

(A) word processing software package
(B) slideshow presentation software package
(C) relational database management software package
(D) spreadhseet software package

27. When adding fields to a table, which view would you work in?

(A) Datasheet view
(B) Design view
(C) Print view
(D) Both A and B

28. In a relationship map, you have a primary key in each table. What is a primary key?

(A) A field that is the primary field in its own table, but shows up in another table
(B) The second field in each table of a database
(C) The first field in each table of the database
(D) The last field in each table of the database

29.

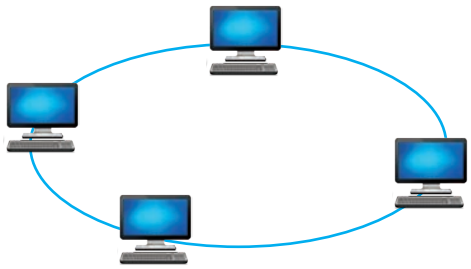

Which of the following networking topology is displayed in this diagram?

(A) Star

(B) Bus

(C) Mesh

(D) Ring

30.

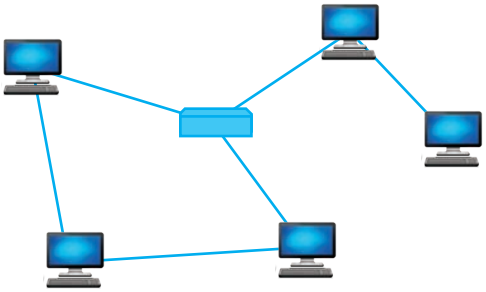

The networking topology shown in this figure is known as _____.

(A) Mesh

(B) Star

(C) Bus

(D) Token Ring

31. A popular method knows as double-dabble method also knows as _____:

(A) Divided-by-one method (B) Divided-by-two method

(C) Both (D) None of these

32. Which method is used to convert a large decimal number into its binary equivalent:

(A) Double dabble method (B) Divided-by-two-method

(C) Both (A) and (B) (D) None of these

33. Which of the following is NOT a type of SRAM?

(A) Async SRAM (B) EDO SRAM

(C) Sync SRAM (D) Pipeline Burst SRAM

34. _____ is both static and non-volatile.

(A) DRAM (B) RAM

(C) ROM (D) Cache

35. What tag is used to list individual items of an ordered list?

(A) LI (B) OL

(C) UL (D) None of above

36. Which of the following is not a valid alignment attribute?

(A) Left (B) Right

(C) Top (D) All of above

37. What is the shortcut key to split a table?

(A) Ctrl + Alt + Enter (B) Ctrl + Shift + Enter

(C) Alt + Shift + Enter (D) Alt + Space + Enter

38. Which key is used to increase left indent?

(A) Ctrl+I (B) Ctrl+M

(C) Alt+I (D) F10

39. You can change column width, but you cannot change row height.

(A) True (B) False

(C) All of these (D) None of these

40. True or False: You can use numbers or cell references in formulas.

(A) True (B) False

(C) All of these (D) None of these

SECTION–B

41.

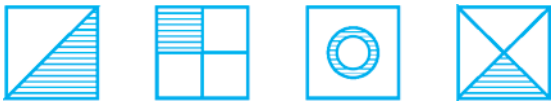

Which of the following designs can be made using 4 out of 5 given set of tiles?

(A) 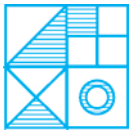

(B) 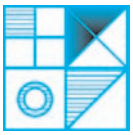

(C) 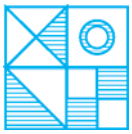

(D) None of these

42.

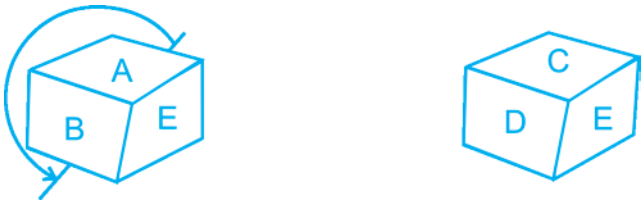

The face of this dice show letters A, B, C, D, E and F. Letter on the face opposite to the face showing the letter E is

(A) C (B) A

(C) F (D) B

43. A watch reads 4:30. If the minute hand points East, in what direction will the how hand point?

(A) North (B) North-West

(C) South-East (D) North-East

34. Reaching the place of meeting on Tuesday 15 minutes before 08:30 hours, Anju found herself half an hour earlier than the man who was 40 minute late. Whate was the scheduled time of the meeting?

(A) 8:00 hrs (B) 8:05 hrs

(C) 8:15 hrs (D) 8:45 hrs

35. An accurate clock show 8 o'clock in the morning. By how many degrees, the hour hand would have rotated when the clock shows 2 o'clock in the afternoon?

(A) 144° (B) 150°

(C) 168° (D) 180°

36. Music : Harmonium : : ?

(A) New : Editor (B) Write : Pencil

(C) Food : Cooking (D) Writer : Book

37. 2886 : 2900 | 4316 : 4300 | 7263 : ?

(A) 7300 (B) 7200

(C) 7000 (D) 8000

38. LM5 : M4L | AB2 : BIA | XY8 : ?

(A) XY7 (B) 74X

(C) Y7X (D) 49X

39.

ABDC	EFHG	IJLK	MNPO	?

(A) QRST (B) QRTS

(C) TSRQ (D) QROP

40. Marks : Student | ? : Waiter

(A) Descipline (B) Tip

(C) Smile (D) Order

Note: The actual Question Paper will translated in Hindi at the time of exam.

Darken your choice with HB Pencil

| | | |