NATA , ARCHITECTURE
APTITUDE COACHING CENTRE
Apto - inn
"Path of Creativity is the best walkway in to the Future"
www.aptoinn.in
917630 1689 / 98847 22837 / 91765 62187

Nata & J.E.E - B.Arch portions covered

We provide the students with the best coaching for the NATA - B.arch aptitude entrance exam & J.E.E –B.Arch exam. The coaching is taken up by Professors from reputed architecture colleges, practicing architects and eminent artists.

We also guide the students for the NATA Application, NATA study materials, Best Architecture colleges, nata test centres, nata scoring process, scope of architecture, nata exam dates, nata sample question papers, nata syllabus, nata online exam e.t.c.

***Course options**:* One Month/15 days /Week end/One year online course/Study materials

***Our Branches**:* **Chennai** (Tambaram/Saidapet/Anna nagar/Adyar / **Coimbatore** / **Salem**

AESTHETIC SENSITIVITY MODEL PAPER – 5

Note:These questions are the collections of student's contributions from different forums & websites

NATIONAL APTITUDE TEST IN ARCHITECTURE

PART – A - 40 Questions MARKS : 100 TIME: Maximum one Hour

NATA SAMPLE TEST QUESTION PAPER - 1

1.

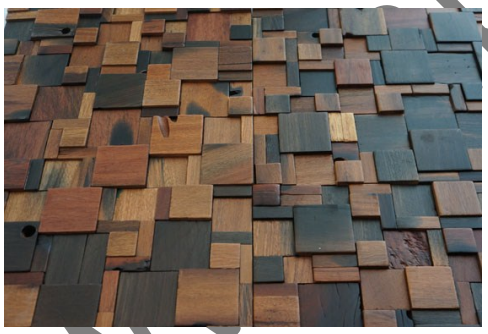

Identify the material given below.

(a) Granite

(b) Wood

(c) Terracotta

(d) Mosaic

2.

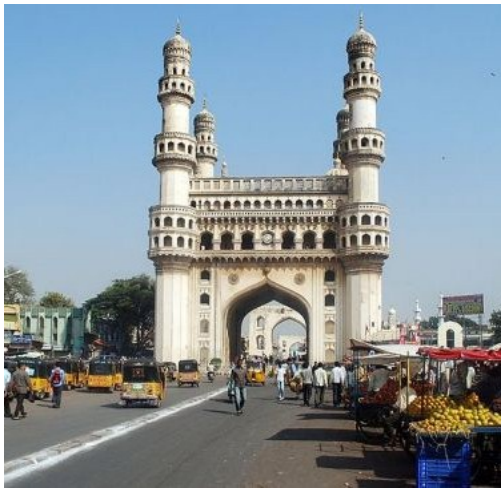

Identify the building given below.

www.aptoinn.in

(a)India gate

(b)Gate way of India

(c)Charminar

(d) None of these

3.

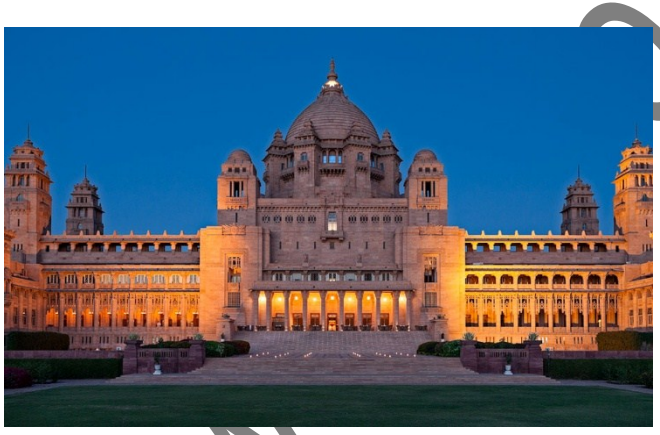

Identify the given building

(a) Umaid bhawan palace

(b) Rambagh palace

(c) Lalgarh palace

(d)Mysore palace

4.

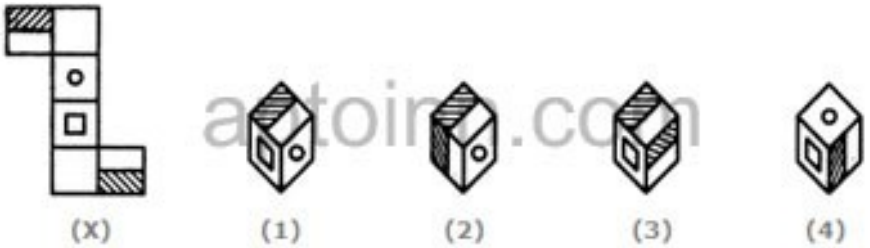

Choose the box that is similar to the box formed from the given sheet of paper (X).

www.aptoinn.com

(a) 1 only

(b) 2 only

(c) 3 only

(d) 4 only

5.

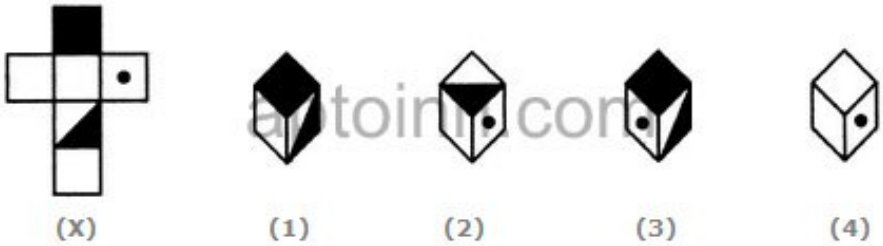

Choose the box that is similar to the box formed from the given sheet of paper (X).

(a) 1 and 3 only
(b) 2,3 and 4 only
(c) 2 only
(d) 3 and 4 only

6.

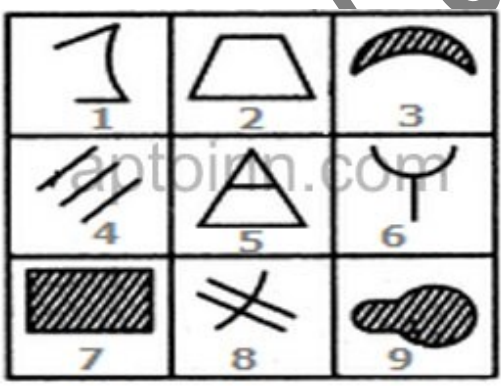

Group the given figures into three classes using each figure only once.

(a) 1,3,6 ; 4,5,8 ; 2,7,9
(b) 2,3,9 ; 4,5,8 ; 1,6,7
(c) 1,6,8 ; 3,7,9 ; 2,4,5
(d) 3,8,9 ; 1,2,7 ; 4,5,6

7.

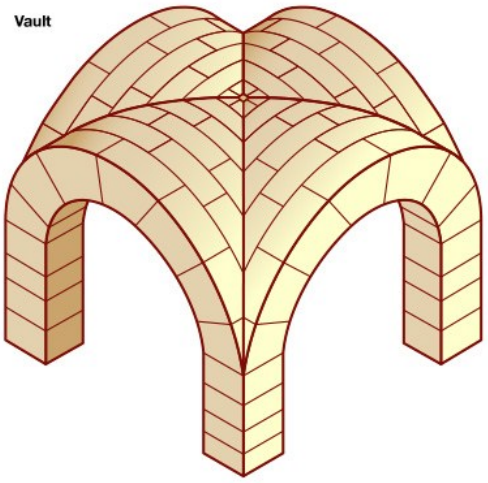

Identify the type of vault given below.

(a) Catenary vault
(b) Groined vault
(c) Segmental vault
(d) Domical vault

8. Which one is not architectural software?

(a) Show case
(b) Auto cad
(c) Vasari
(d) None of these

9. Which one is deep foundation among the following options?

(a) Pier foundation
(b) Strip foundation
(c) Raft foundation
(d) Pad foundation

10. Which one is not an alloying elements of aluminium?

(a) Copper
(b) Zinc
(c) Manganese
(d) Bronze

11. A free-standing structure sited a short distance from a main residence ,is known as ……

(a) Kiosk
(b) Pavilion
(c) Foyer
(d) Sit out

12.

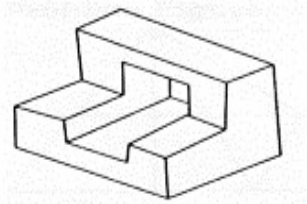

Count the no of surfaces in the given image

www.aptoinn.com

(a) 12
(b) 13
(c) 14
(d) 15

13.

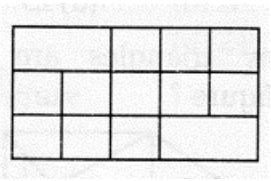

Count the no. of squares in the given image.

(a) 10
(b) 16
(c) 14
(d) None of the above

14.

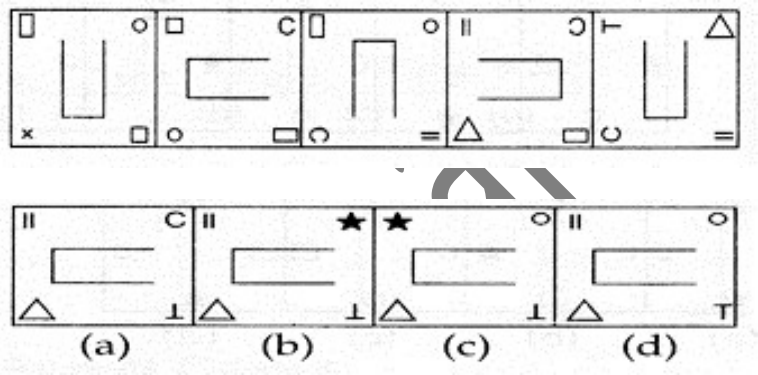

Which figure must come after the problem figure if the sequence is continuous?

15.

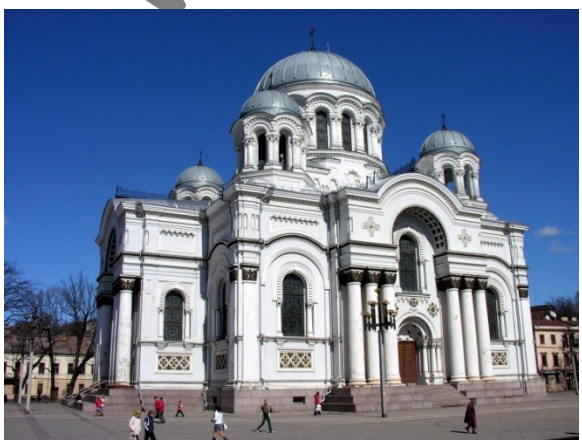

Which type of architecture is this?

www.aptoinn.com

(a) Romanesque
(b) Byzantine
(c) Renaissance
(d) gothic

16.

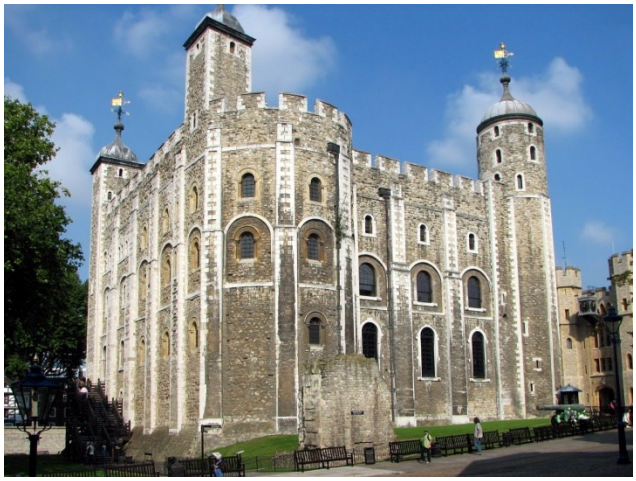

Identify the image given below.

(a) Tower of London
(b) Abbay Aux Hommes
(c) Notre Dame, Paris
(d) Milan Cathedral

17. Philosophy of Mies van der Rohe is……..

(a) Less is more
(b) Form follows function
(c) None of these
(d) Surrealism

18.

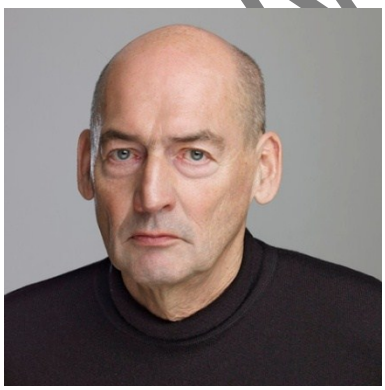

Find this architect name.

(a) Kenzo tange
(b) Alvar Aalto
(c) Rem Koolhas
(d) Daniel Libeskind

19. Find out the odd one.

www.aptoinn.com

(a) Temperature
(b) Humidity
(c) Wind
(d) Weather

20. Young's modulus is also known as……

(a) Bulk modulus
(b) Elastic modulus
(c) Modulus of rigidity
(d) None of these

21. Fill in the blanks:

"…….. describes the pulling force exerted by each end of a string, cable, chain, or similar one-dimensional continuous object, or by each end of a rod, truss member, or similar three dimensional object."

(a) Tension
(b) Compression
(c) Torsion
(d) Strain

22. A is thrice as good as workman as B and therefore is able to finish a job in 60 days less than B. Working together, they can do it in:

(a) 20 days
(b) 22.5 days
(c) 25 days
(d) 30 days

23. An accurate clock shows 8 o'clock in the morning. Through how may degrees will the hour hand rotate when the clock shows 2 o'clock in the afternoon?

(a) 144 degree
(b) 150degree
(c) 168degree
(d) 180degree

24. Out of 7 consonants and 4 vowels, how many words of 3 consonants and 2 vowels can be formed?

(a) 210
(b) 1050
(c) 25200
(d) 21400

25. The length of the bridge, which a train 130 metres long and travelling at 45 km/hr can cross in 30 seconds, is:

(a) 200m
(b) 225m

www.aptoinn.com

(c) 245m
(d) 250m

26.

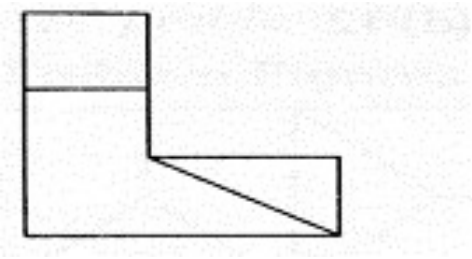

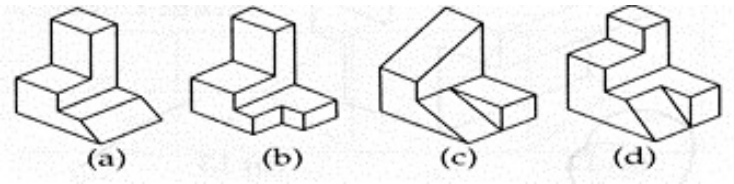

Find the isometric view of the given elevation image.

27.

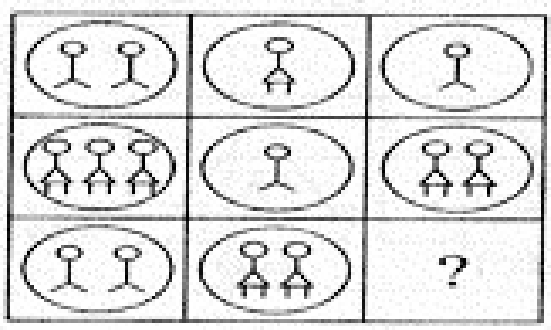

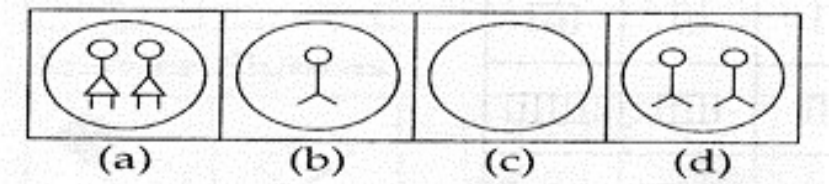

Find out the next image from the options given below.

28.

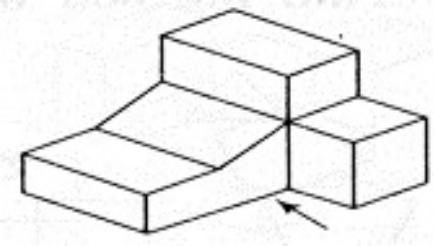

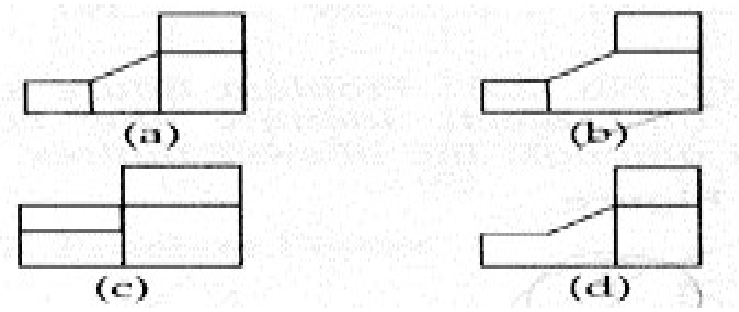

Find out the correct elevation of the given isometric view.

www.aptoinn.com

29.

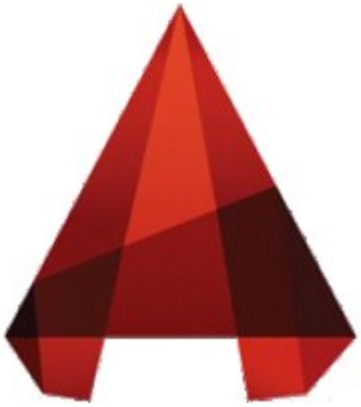

Identify the logo

(a) Archi cad
(b) Auto cad
(c) Adobe Photoshop
(d) Revit architecture

30.

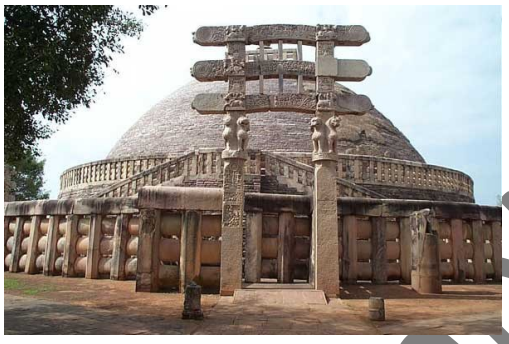

Identify the image given below.

(a) Sarnath stupa
(b) Sanchi stupa
(c) stupa borobudur
(d) Amaravati stupa

31. What was your reaction ___ the death of Diana, Princess of Wales?

(a) From
(b) In
(c) For
(d) To

32. Giving knives or things that cut ___ a wedding present is considered bad luck.

(a) As..
(b) After
(c) Before
(d) In

33. I can sell you some bananas but only ___.

(a) Little

www.aptoinn.com

(b) Few
(c) A few
(d) A little

34. It has been five years since I last ___ French.

(a) Was speaking
(b) Spoke
(c) Have been speaking
(d) Have spoken

Choose the word which is most nearly the SAME in meaning as the word given

35. ARDUOUS

(a) Hazardous
(b) Difficult
(c) Different
(d) pleasurable

36. DEGRADING

(a) demeaning
(b) Lowering
(c) corrupting
(d) minimizing

In each question below a sentence broken into five or six parts. Join these parts to make a meaningful sentence. The correct order of parts is the answer.

37.

1. him 2. the 3. to

4. charge 5. handover

(a) 42531
(b) 52431
(c) 41352
(d) 51342

38. In the following question choose the word which is the exact OPPOSITE of the given words

ENORMOUS

(a) Soft
(b) Average
(c) Tiny
(d) Weak

39.

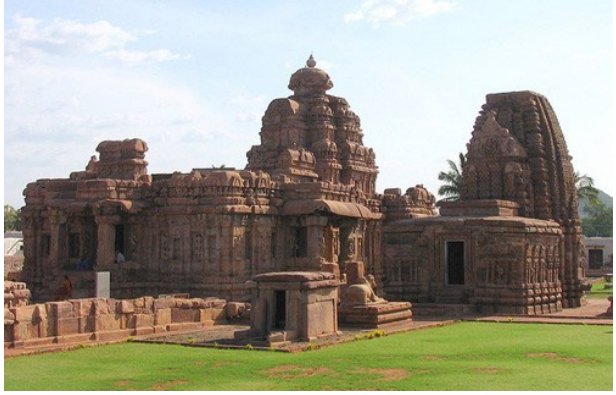

Identify the image given below:

www.aptoinn.com

(a) Pattadakkal
(b) Hampi
(c) Badami caves
(d) Lakkundi

40.

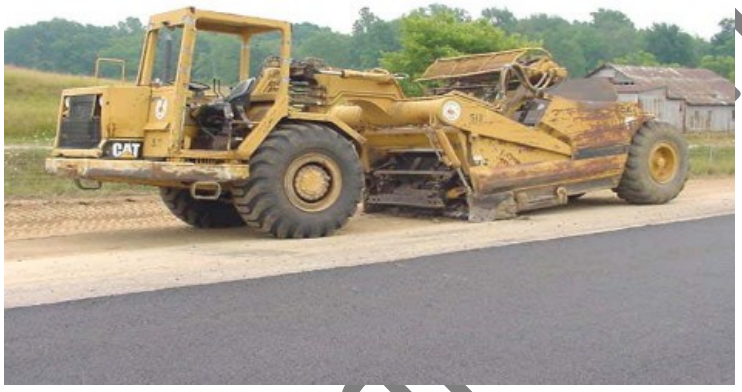

Identify the image given image below:

(a) Pneumatic Tire Roller
(b) Earthmover
(c) Sheepsfoot Compactor
(d) Single Drum Vibratory Roller

www.aptoinn.com

ANSWERS TEST - 5

1	B	5	C	9	A	13	D	17	A	21	A	25	C	29	B	33	C	37	B
2	C	6	C	10	D	14	D	18	C	22	B	26	C	30	B	34	B	38	C
3	A	7	B	11	B	15	B	19	D	23	D	27	C	31	D	35	B	39	A
4	A	8	D	12	B	16	A	20	B	24	A	28	D	32	A	36	B	40	B

APTOINN NATA study materials:

- **10 days** Consolidated NATA EXAM Preparation Material
- 01 month NATA -**CRASH COURSE** Preparation materials
- 100 days NATA - **TARGET COURSE** Preparation materials
- 06 months NATA - **ORIENTATION COURSE** Preparation materials.
- 01 year NATA - **EXPERTISE COURSE** Preparation materials.
- 02 years NATA- **MASTER** Preparation materials.

Which is the best package for me? What is the rate of the packages? How can I purchase them from aptoinn? : Visit www.aptoinn.com to know get answers to all your questions.

Online Mock test

Package	Package Description	Rate
BEGINNER PACK	03 NATA ONLINE MOCK TEST + 01 NATA SKETCHING SAMPLE PAPER - Rs.700.	Rs.700
LEARNER PACK	07 NATA ONLINE MOCK TEST + 03 NATA SKETCHING SAMPLE PAPERS - Rs.1500.	Rs.1500
DRILL PACK	15 NATA ONLINE MOCK TEST + 07 NATA SKETCHING SAMPLE PAPERS1 - Rs.2700.	Rs.2700
HIGH SCORE PACK	25 NATA ONLINE MOCK TEST + 12 NATA SKETCHING SAMPLE PAPERS - Rs.4100.	Rs.4100
BRILLIANT PACK	12 NATA ONLINE MOCK TEST + 05 NATA DRAWING SAMPLE PAPERS + ACCESS TO APTOINN ONLINE NATA PREPERATION LIBRARY - Rs.12000.	Rs.12000

www.aptoinn.com

SKETCH PACK	09 NATA SAMPLE SKETCHING QUESTIONS WITH DETAILED EVALUATION & MARKINGS. - Rs.999.	Rs.999

What is the rate of the packages? How can I attend these tests?

: Visit www.aptoinn.in to know get answers to all your questions.

Also, Attend the Free Online Mock test provided by Aptoinn to know better about the NATA online Exam pattern.

www.aptoinn.com