10th iOM 17 International Olympiad of Mathematics

Presented by: SILVER ZONE FOUNDATION NEW DELHI - INDIA

Organized by: Mathematics Olympiad Foundation
New Delhi, India
For supremacy in Mathematics
www.silverzone.org

CLASS : 4 (SYLLABUS & SAMPLE QUESTIONS)

Number Sense & Numeration, Operation on Numbers, Roman Numerals, Factors and Multiples, Fraction, Decimals, Money, Unitary Method, Geometrical Concepts, Area and Perimeter of Geometrical Figures, Graphical Representation of Data, Data Handling, Reasoning & Aptitude.

The Actual Question Paper Contains 50 Questions. The Duration of the Test Paper is 60 Minutes.

1. A is less than B, B is less than C, C is less than D, D is greater than E, E is equal to A. Then choose the correct option

(A) C is smallest among A, B, C, D and E
(B) C is less than A
(C) D is greater among A, B C, D and E
(D) All of these
(E) None of these

2.

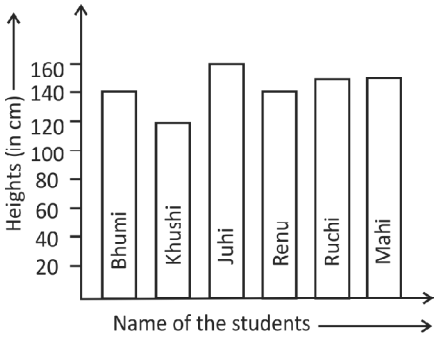

The following bar graph shows the height of 6 girls in a class. In a sporting event only those girls can participate who have height of 138 cm. Find how much height the shortest girl given in the graph needs to increase to participate in the competition?

(A) 20 cm (B) 18 cm
(C) 16 cm (D) 14 cm
(E) None of these

3.

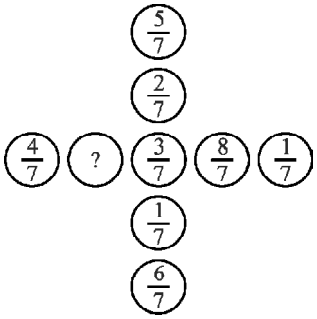

In the figure given below two arms intersect each other. Fill in the blank with correct number so that the sum of each arm is the same.

(A) $\frac{5}{7}$ (B) $\frac{3}{7}$
(C) $\frac{1}{7}$ (D) $\frac{2}{7}$
(E) None of these

4. Y is 5 times of X. When Y is divided by 45, the quotient is 278 and the remainder is 35. Find the value of X + Y.

(A) 15054 (B) 12054
(C) 16054 (D) 18054
(E) None of these

5. The desks in a classroom are arranged in straight rows. John is in the third row from the front and the fourth row from the back. He is also third from the left end of a row and fifth from the right. How many desks are in the classroom?

(A) 24 (B) 30
(C) 35 (D) 42
(E) 56

6.

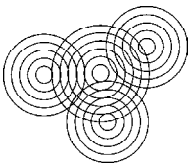

How many circles are there in the following figure?

(A) 20 (B) 21
(C) 22 (D) 23
(E) None of these

7. Write the Roman Numeral for 1176.

(A) MXXVI
(B) MLXXVIC
(C) MCILXX
(D) MCLXXVI
(E) None of these

8. Which pair of numbers makes the given mathematical statement true?

$\square \div 11 = \bigcirc$

(A) $\boxed{11}$ and $\bigcirc 11$
(B) $\boxed{111}$ and $\bigcirc 10$
(C) $\boxed{1111}$ and $\bigcirc 110$
(D) $\boxed{1111}$ and $\bigcirc 101$
(E) None of these

9. Price of 15 maths book is $825 and the price of 19 science book is $855. Jack buys 3 maths book and 2 science book, how much he has to pay?

(A) $ 250
(B) $ 260
(C) $ 265
(D) $ 255
(E) None of these

10.

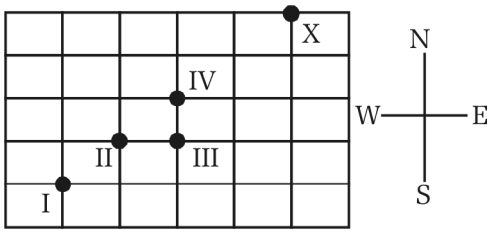

In the grid below, I took 2 steps east, 2 steps north, one step east and one step north and reached X. Where did I start?

(A) I
(B) II
(C) III
(D) IV
(E) None of these

ANSWERS

1. (C)	2. (B)	3. (C)	4. (A)	5. (D)	6. (B)	7. (D)	8. (D)	9. (D)	10. (B)