Delhi Public School, Gwalior

Class – III

Subject – Environmental Studies

Model Test Paper

Time- 1 Hr. 30 min.

Name_____ Sec_____Roll no_____ Date_____

I. Observation.

(A)

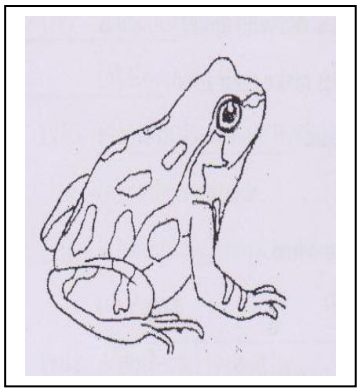

(a) Identify the animal.

_____.

(b) It _____ on its legs to move around.

(c) It can live both on land and in _____.

(B)

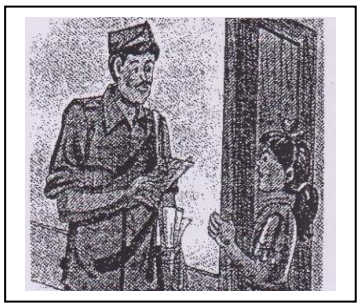

(a) Identify the helper. _____

(b) He works in a _____.

(c) He delivers our _____.

II Fill in the blanks.

(a) A _____ helps to build our houses.

(b) Bees give us _____.

(c) _____ protects and nourishes the seeds.

(d) _____ make the plant look beautiful.

(e) Rose plant is a _____.

(f) Some couples _____ children and raise them as their own.

(g) All family members _____ each other.

(h) _____ leaf is used as a plate to eat food.

(i) Old Age Day is celebrated on _____.

(j) _____ script is used by blind people to read and write.

III (i) Answer in one word.

(a) I make food for the plant. Who am I? _____

(b) I can copy a man's voice. Who am I? _____

(c) I treat the animals when they are sick. Who am I? _____

(d) Name the process by which plants make their food._____

(e) Which stick is used by blind people? _____

(ii) Read the hint and complete the word.

(a) She takes care of the patients. _____u_____ _____e

(b) This type of family is always a big family. ____ ____ i ____ t

(c) He works on farm to grow food. F____ ____ ____ er

(d) We eat the stem of this plant. S ___ ___ a____ c ____ ____ e

(e) It has a broad and flat beak. ____ ____ c ____

IV State whether the statement is True or False.

(a) A crocodile can live only in water. _____

(b) Cows and buffaloes give us eggs. _____

(c) A mechanic works in a garage. _____

(d) We should take care of our pets. _____

(e) People who cannot hear are called dumb. _____

(f) Mother's sister's children are our cousins. _____

(g) Cuckoo lays eggs in crow's nest. _____

(h) Perfumes are made from jute plants. _____

(i) Louise Braille was born in the year 1806. _____

(j) Water melon is a creeper. _____

V Choose and tick (✓) the correct option.

(i) We eat the roots of _____.

(a) radish (b) ginger (c) mango

(ii) A person who designs buildings.

(a) Doctor (b) Architect (c) Teacher

(iii) In which of these occupation whole family is involved?

(a) Teaching (b) Nursing (c) Sculpting

(iv) It anchor the plants into the soil.

(a) Root (b) Stem (c) Flower

(v) Plants make the air fresh by giving _____.

(a) carbon-dioxide (b) oxygen (c) nitrogen

(vi) It has strong, sharp and hooked beak to tear the flesh.

(a) Parrot (b) Sparrow (c) Vulture

(vii) A push-cart is used by _____.

(a) green-grocer (b) barber (c) cobbler

(viii) A person who drives the car is _____.

(a) gardener (b) chauffeur (c) cook

(ix) World White Cane Day is celebrated on _____.

(a) 15th November (b) 15th January (c) 15th October

(x) Louise Braille was born in the village of _____.

(a) France (b) Japan (c) India

VI (i) Give reasons.

(a) People who cannot see or hear are differently abled because _____

_____

(b) A woodpecker has a chisel like beak because _____

_____

(ii) Circle the odd one out.

(a) snakes, spiders, cockroaches, crocodiles

(b) bitter gourd, mango, coconut, banana

VII Identify the pictures.

(A)

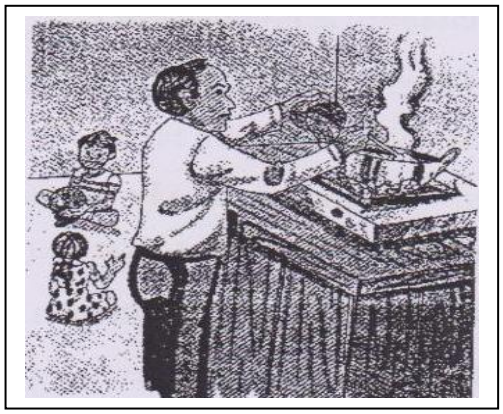

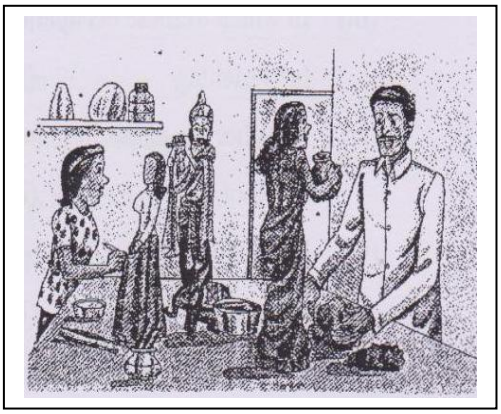

_____ _____

(B) Twisted questions.

(a) Doctor : hospital : : farmer : _____

(b) Cardiologist : heart : : dentist : _____

VIII Define the following terms.

(a) Extended family -_____

_____

(b) Braille script -_____

_____

_____

_____

(c) Pet animals - _____

_____

_____

_____

IX Answer the following questions.

(a) What is a small family?

_____

_____

_____

(b) Who are domestic helpers?

_____

_____

_____

(c) How do family members take care of each other?

_____

_____

_____

_____

(d) Write different uses of leaves.

_____

_____

_____

_____

_____

(e) What helps bird to fly?

_____

_____

_____

_____

_____

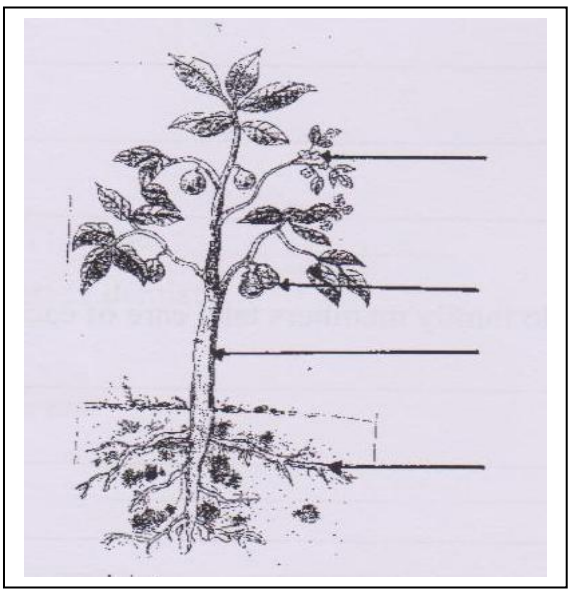

X (a) Label the diagram shown.

<u>Parts of a Plant</u>

(b)

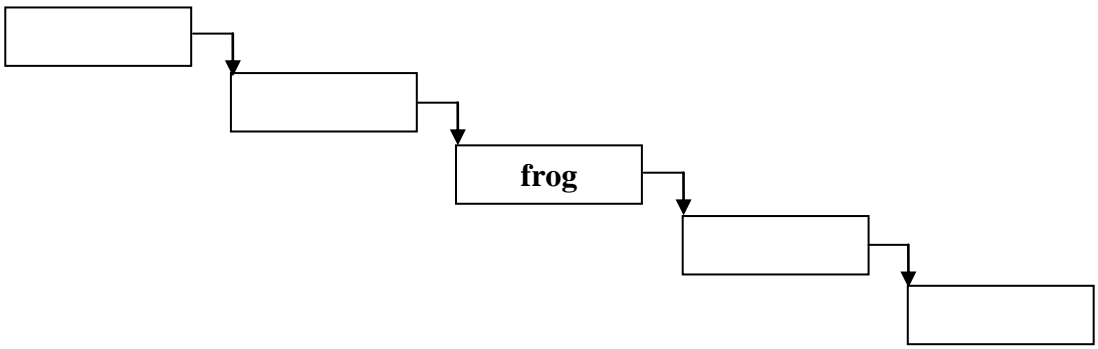

Complete the food chain:

(c)

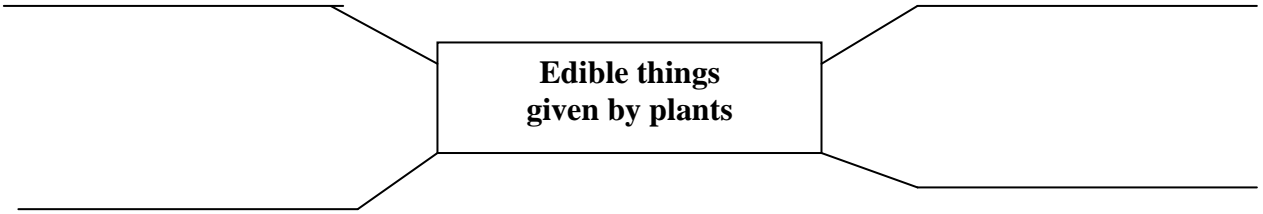

Complete the Web Chart.

XI Draw and label the diagrams.

(a) Any one place of your neighbourhood.

(b) Edible stem.