DELHI PUBLIC SCHOOL, GWALIOR
MODEL TEST PAPER
CLASS – I
SUBJECT: MATHS

Name……Sec……Roll no……... Date……

I. A. Fill in the blanks.

(a) The sign of division is [ ].

(b) The answer of multiplication is _____.

(c) There are _____ days in a week.

(d) The answer of addition is _____.

B. Match the following.

(a) 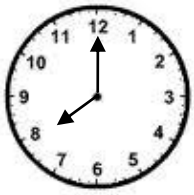 balance

(b) 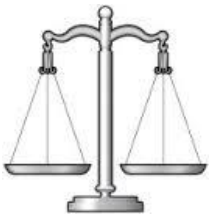 8 o'clock

(c) 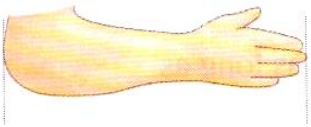 footspan

(d) 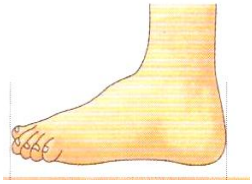 cubit

C. Write 'True' or 'False'.

(a) When we add 0 to any number, the answer is the next number. _____

(b) Tuesday comes after Monday. _____

(c) 3+3+3+3 is the same as 4 × 3. _____

(d) The sign of subtraction is [×]. _____

II. Mental Maths:

A. Count forward to find the answer.

(a)

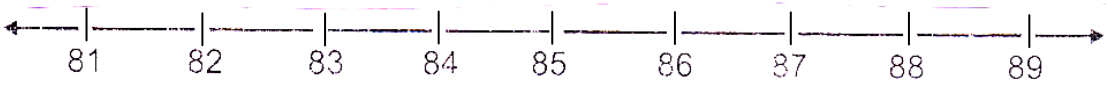

82 + 5 = ☐

(b)

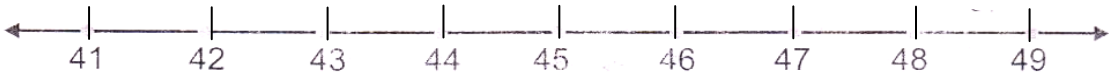

45 + 4 = ☐

B. Add the following.

(a)

T	O
1	7
+	5

(b)

T	O
7	3
+	2

(c)

	T	O
	6	2
+	2	1

(d)

	T	O
	5	0
+	0	6

C. Count backward to subtract.

(a)

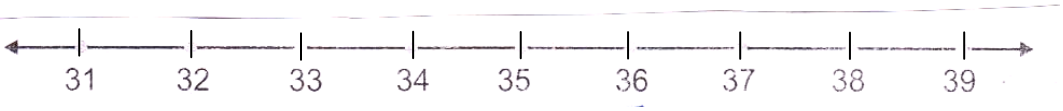

39 – 6 = ☐

(b)

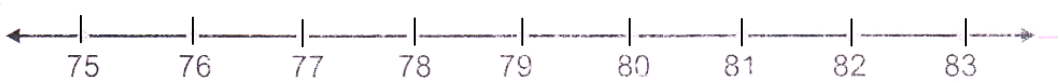

83 – 2 = ☐

D. Dodging tables:

(a) **7 X 2 =** ☐

(b) **6 X 1 =** ☐

(c) **8 X 8 =** ☐

(d) **9 X 5 =** ☐

E. Write as multiplication sentence.

(a)

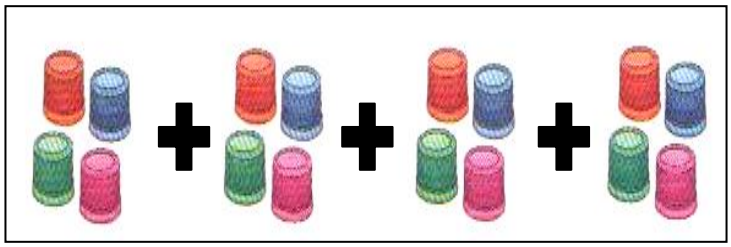

_____ × _____ = ☐

(b)

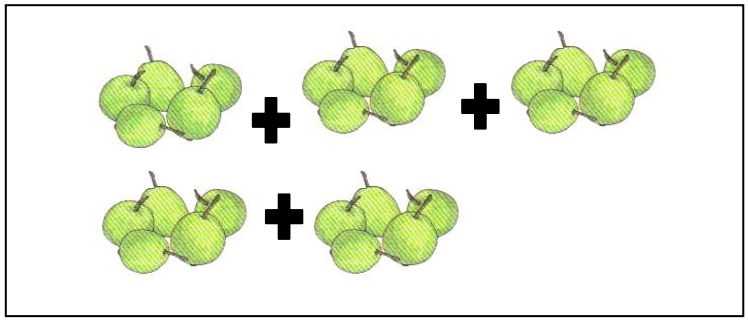

_____ × _____ = ☐

F. Subtract the following on the abacai.

(a)

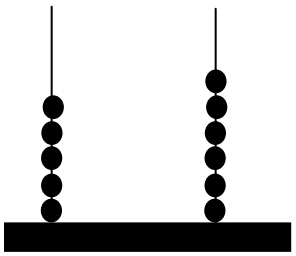

T O

56 – 23 = ☐

(b)

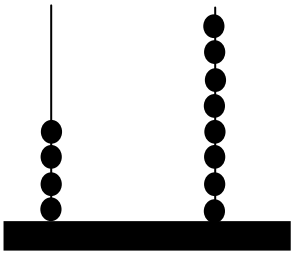

T O

48 – 21 = ☐

G. Put the correct sign [< , > , =].

(a)

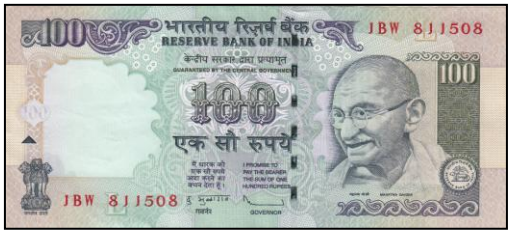

☐

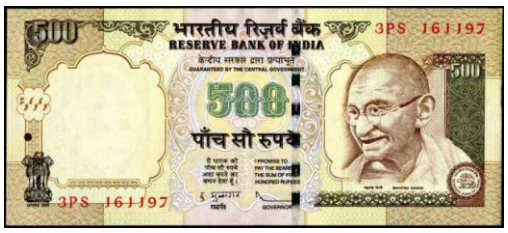

(b)

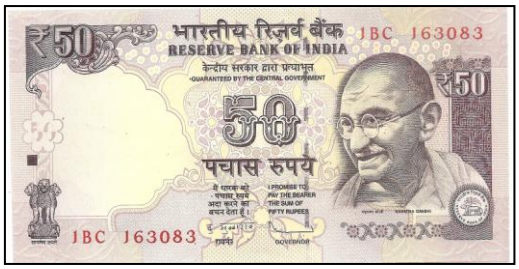

☐

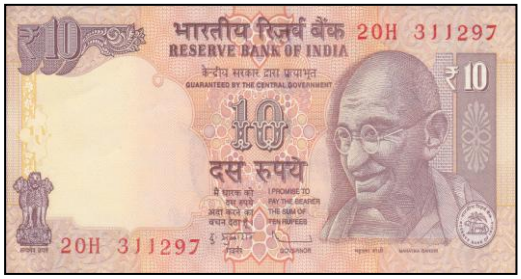

H. Multiply the following.

(a)

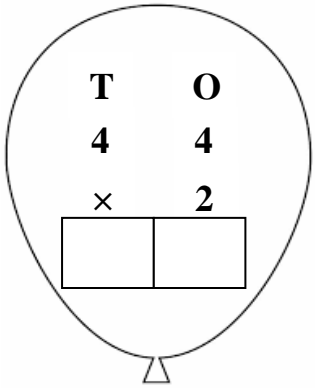

(b)

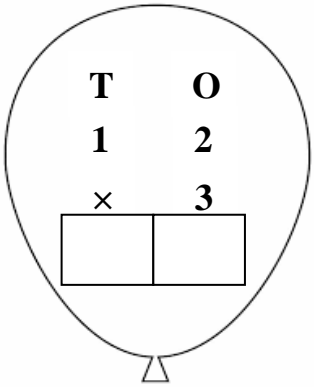

(c)

T	O
	7
×	4

(d)

T	O
3	1
×	2

I. Arrange the following in decreasing order.

(a) **96 91 89 95**

(b) **5 85 48 41**

J. Solve the following.

(a) **28 + 10 =**

(b) **42 – 10 =**

(c) **56 – 10 =**

(d) **11 + 10 =**

III.A. Word Problems:

(a) Rita saved 52 coins and Ravi saved 21 coins. How many total number of coins were saved?

		T	O
Rita saved coins			
Ravi saved coins			
Total coins saved			

(b)

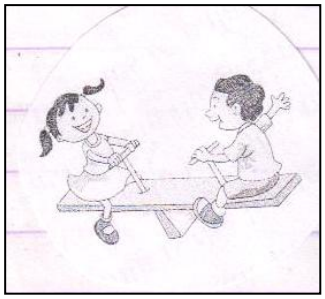

There are 6 see-saws. 2 children are playing on each see-saw. How many total children are playing?

	T	O

Ans. _____ children are playing in all.

B. Do as directed.

1. Draw the minute and hour hands to show the given time.

(a)

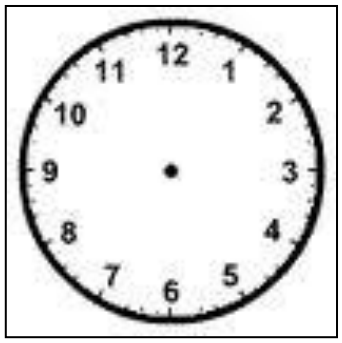

5 o'clock

(b)

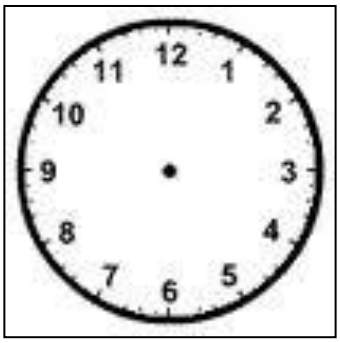

7 o'clock

(c)

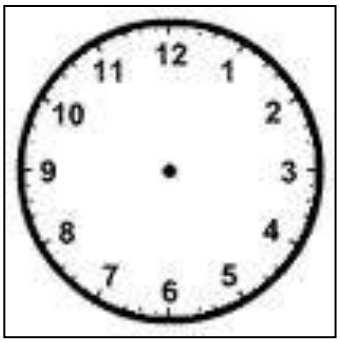

11 o'clock

2. Complete the counting 861 – 880

H	T	O		H	T	O
8	6	1		8	7	1
8	6	4				
				8	7	5
8	6	7		8	7	7
8	6	8				
				8	8	0

IV. Pictorial Questions.

A. Write the time in two ways.

(a)

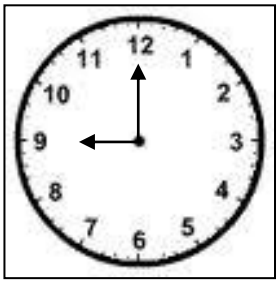

_____

_____

(b)

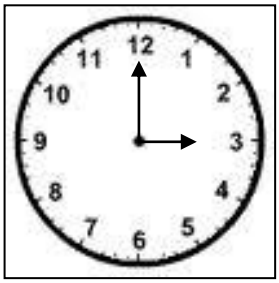

_____

_____

(c)

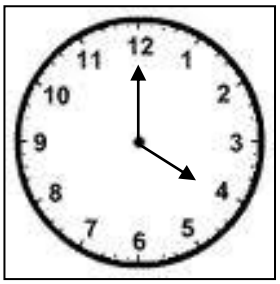

_____

_____

(d)

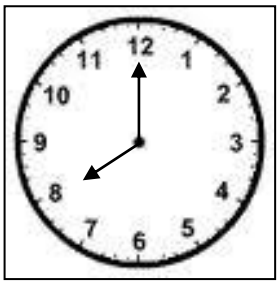

_____

_____

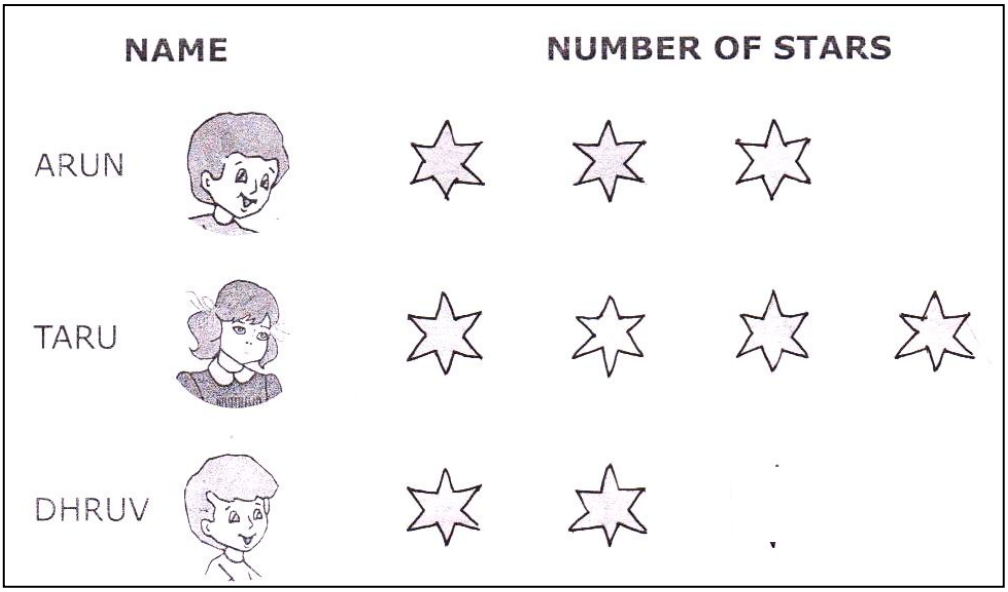

B. Look at the following chart and answer the following questions.

(a) How many stars does Arun have?

Ans. _____ stars.

(b) Who has four stars?

Ans. _____.

(c) Who has minimum stars?

Ans. _____.

(d) How many total stars are there?

Ans. _____stars.

C. Colour the biggest animal in red and the smallest animal in blue.

(a)

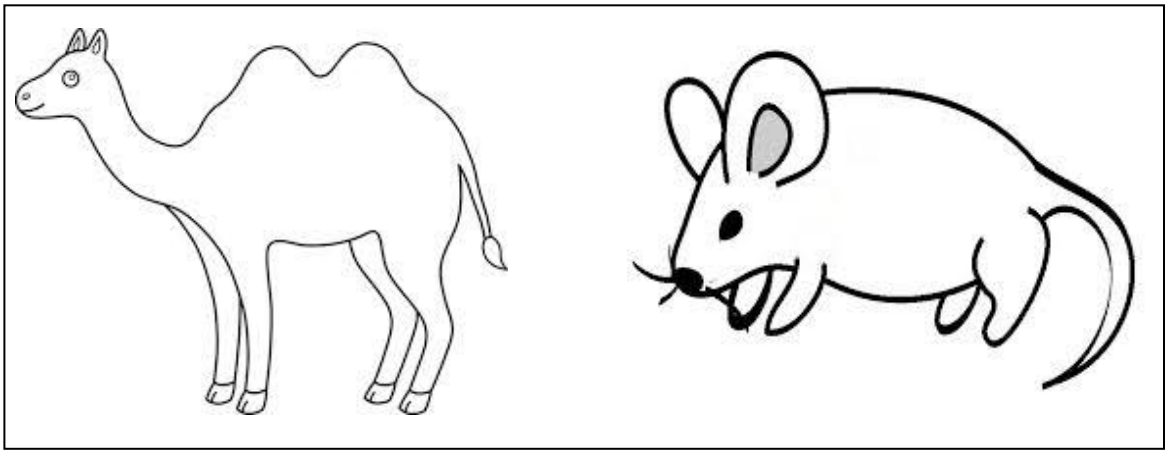

(b)

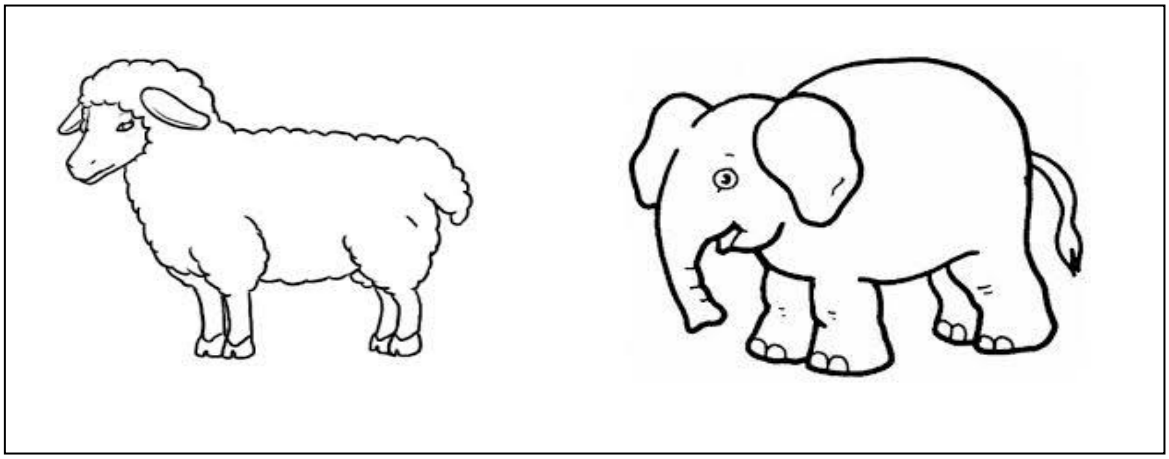

----x----