Correct answers are ticked in green.

CHM-X

GS-2013 (Chemistry)

TATA INSTITUTE OF FUNDAMENTAL RESEARCH

Written Test in **CHEMISTRY - December 9, 2012**
Duration : Three hours (3 hours)

Name : _____ Ref. Code : _____

Please read all instructions carefully before you attempt the questions.

1. Please fill-in details about name, reference code etc. on the answer sheet. The Answer Sheet is machine-readable. Read the instructions given on the reverse of the answer sheet before you start filling it up. Use only HB pencils to fill-in the answer sheet.

2. Indicate your ANSWER ON THE ANSWER SHEET by blackening the appropriate circle for each question. Do not mark more than one circle for any question : this will be treated as a wrong answer.

3. This is a multiple choice question paper with one section having a total of 40 questions. Each correct answer will get you 3 marks. Every wrong answer will get you -1 mark. Marks are not awarded or deducted when a question is not attempted. It is better not to answer a question if you are not sure.

4. We advise you to first mark the correct answers on the QUESTION PAPER and then to TRANSFER these to the ANSWER SHEET only when you are sure of your choice.

5. Rough work may be done on blank pages of the question paper. If needed, you may ask for extra rough sheets from an Invigilator.

6. **Use of calculators is permitted. Calculator which plots graphs is NOT allowed. Multiple-use devices such as cell phones, smart phones etc., CANNOT be used for this purpose.**

7. Do NOT ask for clarifications from the invigilators regarding the questions. They have been instructed not to respond to any such inquiries from candidates. In case a correction/clarification is deemed necessary, the invigilator(s) will announce it publicly.

SOME USEFUL DATA

Avogadro number = 6.02×10^{23} mol^{-1}
RT/F = 0.0257 V at 25°C
Faraday constant = 96500 C/mol
Boltzmann constant $k = 1.38\times10^{-23}$ J K^{-1}

$e = 1.6\times10^{-19}$ C
$h = 6.626\times10^{-34}$ J·s
$c = 3\times10^{8}$ m s^{-1}
R = 8.314 J K^{-1} mol^{-1}

$E_n = -\dfrac{Z^2}{2n^2}$ a.u. for hydrogen like atom

Mass of an electron = 9.109×10^{-31} kg

Average velocity = $\sqrt{\dfrac{8kT}{\pi\cdot m}}$

Standard reduction potential of $Al^{3+} + 3e^- \rightarrow Al$ is −1.66 V at 25°C
Standard reduction potential of $Fe^{2+} + 2e^- \rightarrow Fe$ is −0.44 V at 25°C

---

1. The Friedel-Crafts reactions are common in organic chemistry. Which of the following is expected to be a better catalyst?

   A) $AlBr_3$
   B) AlI_3
   C) $AlCl_3$ ✔
   D) $MgCl_2$

2. If the CO stretching frequency of $Ni(CO)_3(P(OMe)_3)$ is *A*, and that of $Ni(CO)_2(PMe_3)_2$ is *B*, then

   A) *A*>*B* ✔
   B) *A*=*B*
   C) *A*<*B*
   D) None

3.

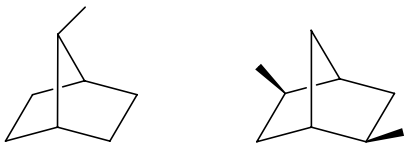

What are the elements of symmetry present in the following molecules and which of them is chiral?

A B

   A) A has a 2-fold rotation axis and B has a plane of symmetry; A is chiral
   B) A has a plane of symmetry and B has a centre of inversion; B is chiral
   C) A has a plane of symmetry and B has a 2-fold rotation axis; A is chiral
   D) A has a plane of symmetry and B has a 2-fold rotation axis; B is chiral ✔

4. The method of initial rates is used to determine the rate law for the reaction given below.

$$2NO\ (g) + 2H_2(g) \rightarrow N_2(g) + 2H_2O(g)$$

The following initial rates were determined at the given partial pressures (p) of reactants.

p_{NO}(mmHg)	p_{H2}(mmHg)	Initial rate (M/min)
200	400	0.46
400	200	0.92
400	400	1.85

These data imply which of the following rate laws?

A) rate = k $p_{NO}\, p_{H2}$
B) rate = k $p_{NO}\, p^2_{H2}$
C) rate = k $p^2_{NO}\, p_{H2}$ ✔
D) rate = k $p^2_{NO}\, p^2_{H2}$

5. The speed of a reaction that involves an enzyme increases as

A) Temperature decreases
B) pH becomes less than optimal
C) Substrate concentration increases ✔
D) All of the above

6.

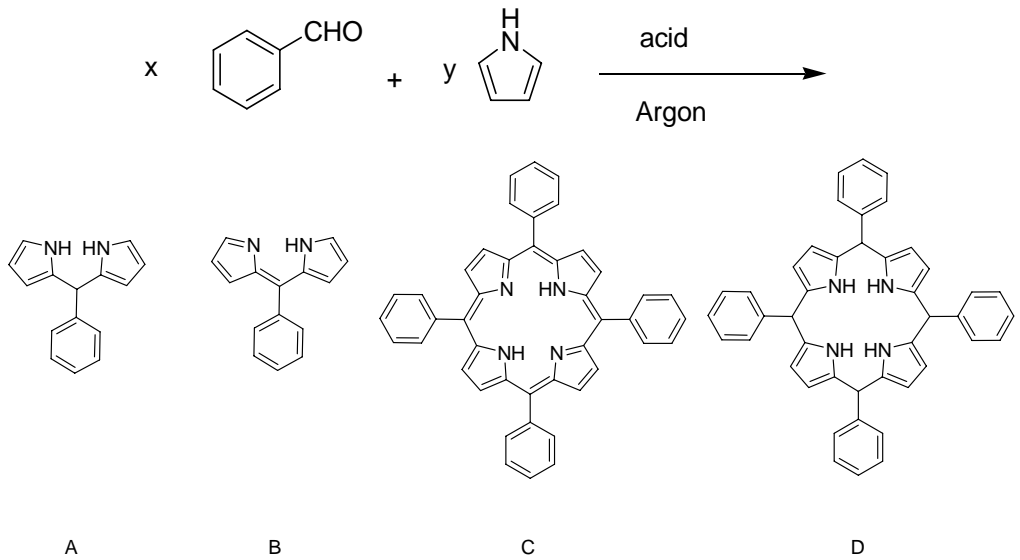

Predict the products of the following condensation reaction where y : x could be either 1 or 2:

A) A and D
B) A and B ✔
C) C and D
D) C and B

7. Which of the following experimental observations best demonstrates the wavelike character of electrons?

A) The photoelectric effect
B) The flow of electrons in a metal wire
C) The diffraction pattern of electrons scattered from a crystalline solid ✔
D) The deflection of an electron beam by electrical plates

8.

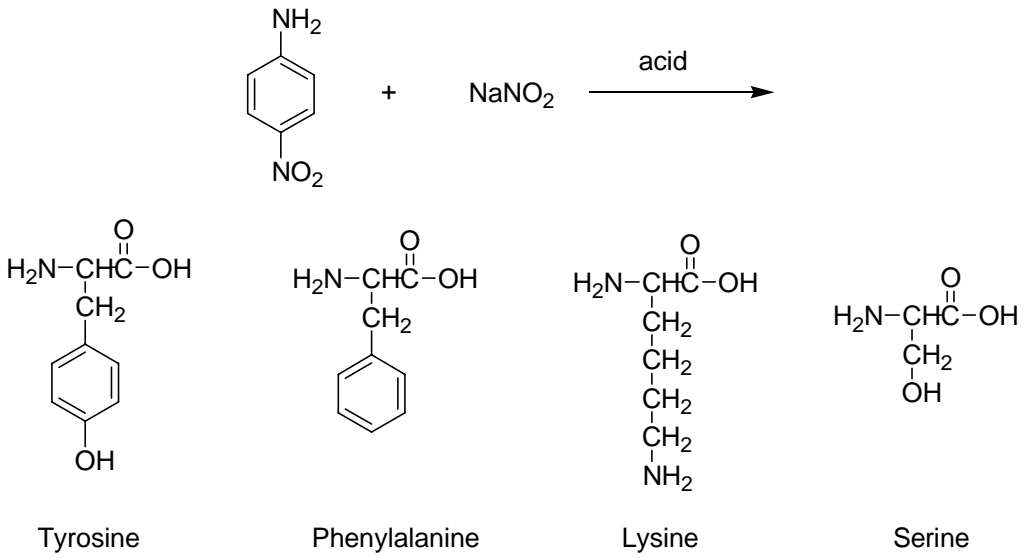

The product of the following reaction will be able to couple with which amino acids?

A) Tyrosine and Phenylalanine ✔
B) Tyrosine and Serine
C) Lysine and Serine
D) Phenylalanine and Lysine

9. Which of the following will be strongest acid in pure liquid HF:

A) H_2O
B) SbF_5 ✔
C) CH_3COOH
D) NaF

10. Which of the following statements is always true regarding conductors and semi-conductors?

A) Semi-conductors are half as good as conductors when comparing their electron mobility.
B) Conductors have large band gaps and semi-conductors have small band gaps.
C) Conductors and semi-conductors do not conduct electricity at high temperatures.
D) None of the above statements are true. ✔

11.

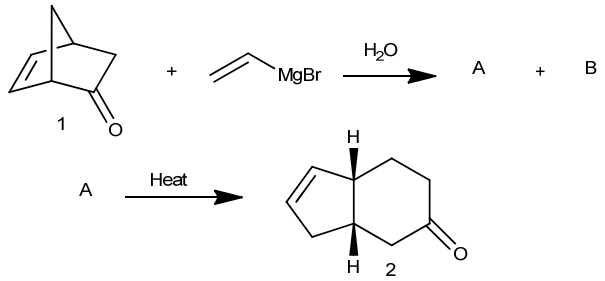

Compound 1 reacts with vinyl Grignard reagent to give two compounds *A* and *B* after hydrolysis. *A* gives compound 2 upon heating. Predict the structure of *A*.

A) 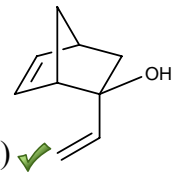

B) 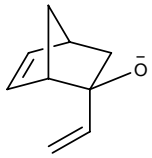

C) 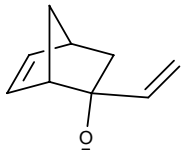

D) 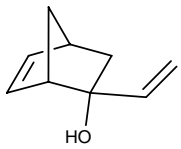

12. Compare the equilibrium bond lengths of AB-type of diatomic molecules N_2, NO, O_2, Cl_2 and CN with their cations (AB^+) and anions (AB^-). Which of the following statements is correct in general?

A) The equilibrium bond lengths of all AB^+ species will be shorter, and that of all AB^- species will be longer than that of the corresponding AB species.
B) The equilibrium bond lengths of all AB^- species will be shorter, and that of all AB^+ species will be longer than that of the corresponding AB species.
C) The equilibrium bond lengths of O_2^+, Cl_2^+ and CN^- ions will be shorter than the corresponding neutral species. The equilibrium bond lengths of N_2^+, NO^+ and Cl_2^- ions will be longer than the corresponding neutral species. ✔
D) The equilibrium bond lengths of O_2^+, Cl_2^+ and CN^- ions will be longer than the corresponding neutral species. The equilibrium bond lengths of N_2^+, NO^+ and Cl_2^- ions will be shorter than the corresponding neutral species.

13. What is the degeneracy of the energy level with n=6 (n being the principal quantum number) in a hydrogenic atom or ion?

A) 16
B) 9
C) 36 ✔
D) 25

14.

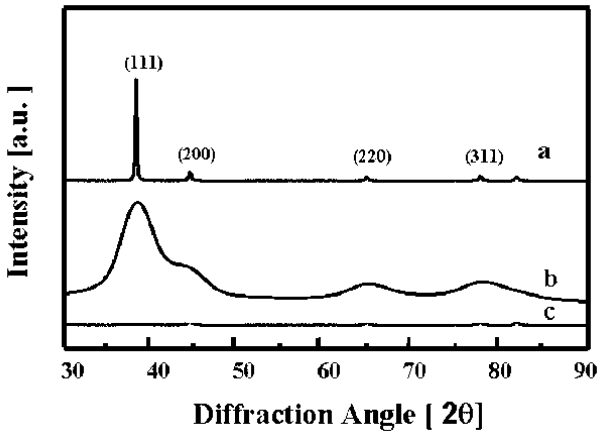

In a chemistry lab, the aim of an experiment was to generate well structured, 5nm sized gold nanoparticles. A student experimented with the following synthesis:

1-nonanethiol ($C_9H_{19}SH$) and $HAuCl_4$ were first mixed (in a molar ratio of 10:1), and then gold ions were reduced by slowly adding $NaBH_4$. In this synthesis, after 2 hours no precipitate was observed and only a very faint pink colloidal solution was obtained. This solution was then evaporated onto a glass slide and the sample characterized by X-ray diffraction.

Given below are three XRD patterns. One out of these three patterns was obtained by the student when he/she characterized the sample on the glass slides. Which statement below is true?

A) The synthesis did not yield gold nanoparticles as there was no precipitate. Therefore, the XRD pattern that will be obtained is that shown as curve (c) – It is almost a flat baseline indicating no product.
B) 5 nm gold nanoparticles were formed and XRD pattern shown as (a) represents the product. It signifies that the nanoparticles are crystalline and the face-centered cubic (fcc) crystal structure can be clearly used to index the peaks.
C) 5 nm gold nanoparticles will show size-dependent line broadening and therefore if the product consisted of such particles, then curve (b) will be obtained. ✔
D) None of the above statements are true.

15. Which of the following statements is true regarding amphiphilic molecules?

A) An amphiphilic molecule consists of both a positive charge and a negative charge.
B) Amphiphilic molecules show spontaneous aggregation behaviour in any solvent and at all concentrations.
C) Amphiphilic molecules are insoluble in water.
D) Amphiphilic molecules are known to form liquid crystals. ✔

16. What terms can arise from the configuration $2p^1 3p^1$?

A) ^3D, ^1D, ^3P, ^1P, ^3S, ^1S ✔
B) ^3D, ^3P, ^3S
C) ^1D, ^1P, ^1S
D) ^1D, ^3P, ^3S

17.

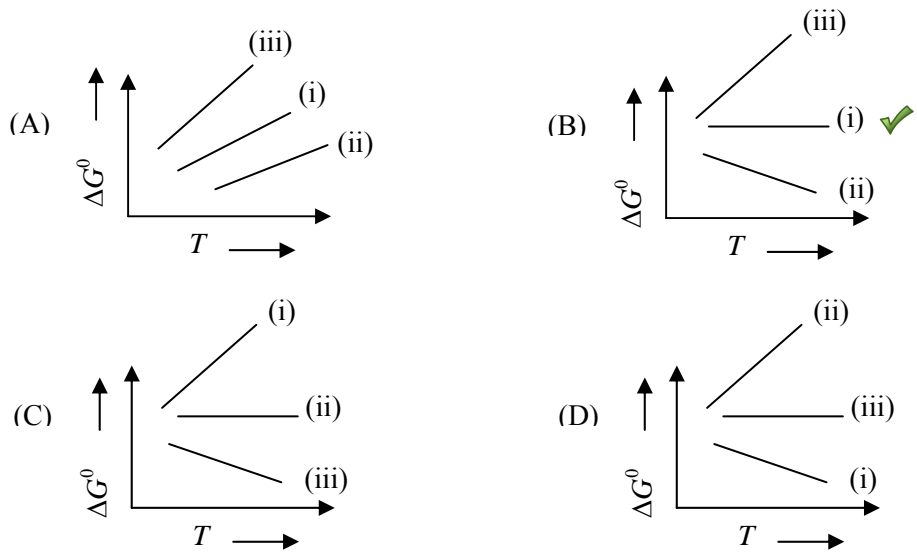

The standard Gibbs free energies of the following reactions, ΔG^0, have been determined at various temperatures.

(i) $C(s) + O_2(g) \rightarrow CO_2(g)$
(ii) $C(s) + \frac{1}{2}O_2(g) \rightarrow CO(g)$
(iii) $CO(g) + \frac{1}{2}O_2(g) \rightarrow CO_2(g)$

Which of the following plots would represent most likely the temperature dependence of ΔG^0?

18. Which statement is true of the ground state of the Co^{2+} ion?

A) The number of unpaired electrons is 0 and the Co^{2+} ion is paramagnetic.
B) The number of unpaired electrons is 0 and the Co^{2+} ion is *not* paramagnetic.
C) The number of unpaired electrons is 3 and the Co^{2+} ion is paramagnetic. ✔
D) The number of unpaired electrons is 3 and the Co^{2+} ion is *not* paramagnetic.

19. Consider a classical harmonic oscillator with a mass m and a force constant k oscillating with a frequency ν. Which of the following statements is NOT true for this system?

A) ν increases if m decreases.
B) The oscillator is most likely to be found at its equilibrium position. ✔
C) The acceleration is maximum at its turning points.
D) ν does not depend on how large the amplitude of the oscillation is.

20.

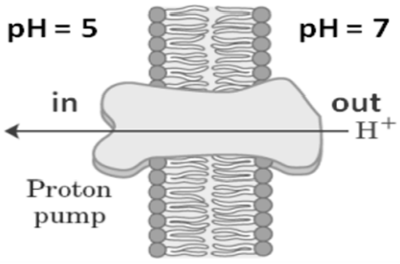

Photosynthesis is a process by which light energy gets funnelled into creating chemical potential for generation of proton gradients across membranes. Suppose photosynthesis is only 0.5% efficient in creating such gradients, calculate how many 530 nm photons will be required to create a pH gradient (per mole) as shown below across a cellular membrane under ambient temperature of 300 K?

A) 1000 photons
B) 10^{10} photons
C) 10 photons ✔
D) 6 □ 10^{23} photons

21. How many molecules of cetanol (of cross-sectional area 2.58 □ 10^{-19} m^2) can be adsorbed on the surface of a spherical drop of dodecane of diameter 35.6 nm?

A) 6.16 □10^4
B) 1.23 □ 10^3
C) 1.54 □ 10^4 ✔
D) 4.90 □ 10^3

22.

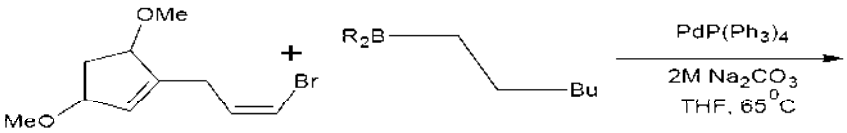

What is the result of the following reaction?

A) 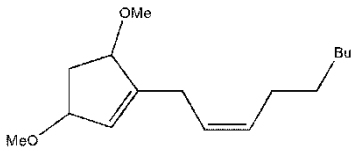

B) 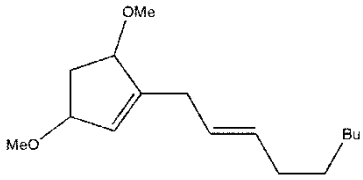

C) Reaction is unfavourable under given reagents
D) A and B both are plausible ✔

23. Sodium metal crystallizes in a cubic unit cell. From X-ray diffraction, the unit cell parameter was determined to be 4.29 Å. If the density of the element is known to be 0.968 g/cm^3, how many atoms are present in each unit cell?

A) Not enough information is given to calculate the value.
B) 1
C) 2 ✔
D) 3

24.

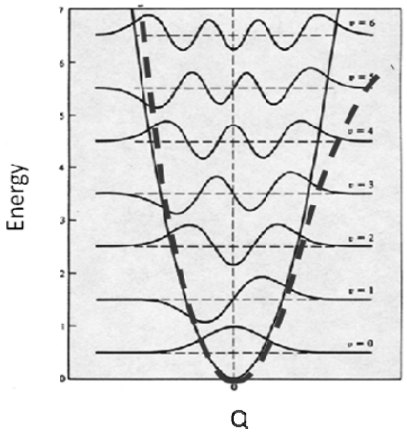

Shown below in solid-line is the harmonic potential of a quantum oscillator for a diatomic molecule. If the harmonic potential is suddenly transformed into Morse potential shown in dashed-line how would the zero point energy and shape of wavefunctions change?

A) Zero-point energy remains the same and wavefunctions do not change.
B) Zero-point energy remains the same but wavefunction reflects a change on the high Q side.
C) Zero-point energy changes and wavefunction reflects a change on the high Q side.
D) Potentials never reflect any change in the shape of the wavefunction ✔

25.

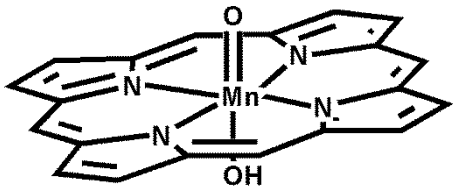

Using crystal field theory, determine the type of d-orbital(s) which will have the lowest energy in the complex shown below. Based on the above, determine the comparative rates of reduction of the Mn(V) to Mn(IV) *versus* Mn(IV) to Mn(III) states.

A) (d_{xy}); Mn(V) to Mn(IV) is slower than Mn(IV) to Mn(III) ✔
B) (d_{xy},d_{yz},d_{zx}); Mn(V) to Mn(IV) is slower than Mn(IV) to Mn(III)
C) (d_z2, d_{x2-y2}); Mn(V) to Mn(IV) is faster than Mn(IV) to Mn(III)
D) (d_{xy}); Mn(V) to Mn(IV) is faster than Mn(IV) to Mn(III)

26. Given three systems, *A*, *B*, and *C*, what could be they if the spacing between the neighbouring energy levels in *A* decreases with increasing energy, while that for *B* is constant, and that for *C* increases with increasing energy?

A) *A*= particle in a one-dimensional box, *B*= harmonic oscillator, *C*=electron in hydrogen atom
B) *A*= electron in hydrogen atom, *B*= harmonic oscillator, *C*= particle in a one-dimensional box ✔
C) *A*= particle in a one-dimensional box, *B*= electron in hydrogen atom, *C*= harmonic oscillator
D) *A*= electron in hydrogen atom, *B*= particle in a one-dimensional box, *C*= harmonic oscillator

27. The following reaction, conducted in a vessel of capacity 10 litre, has reached equilibrium at 330 K.

$$CO(g) + H_2O(g) \Phi CO_2(g) + H_2(g) \qquad \Delta H^0 = -41.2 \text{ kJ}$$

The temperature of the vessel is then increased to 350 K. Which of the following statement is correct before the reaction reaches a new equilibrium at this elevated temperature?

A) The rate constant of the forward reaction will decrease, and the rate constant of the reverse reaction will increase.
B) Concentrations of all the species will increase, but increase will be more for the reactants than that for the products.
C) Both A and B.
D) None of the above. ✔

28.

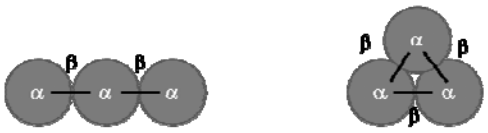

In a Hückel tight binding representation with a single orbital per site and nearest neighbour interactions between sites, the Hamiltonian for a cluster of three Na atoms in linear and triangular forms is written as:

$$\begin{pmatrix} \alpha & \beta & 0 \\ \beta & \alpha & \beta \\ 0 & \beta & \alpha \end{pmatrix} \qquad \begin{pmatrix} \alpha & \beta & \beta \\ \beta & \alpha & \beta \\ \beta & \beta & \alpha \end{pmatrix}$$

Assuming the nearest neighbour coupling $\beta < 0$, which form (linear or triangular) of the cluster is more probable for neutral Na_3 and for the anion Na_3^-?

A) Linear for Na_3 and triangular for Na_3^-
B) Linear for both
C) Triangular for Na_3 and linear for Na_3^- ✔
D) Triangular for both

29. What are the limits of detection of the following common analytical methods used with capillary separations: fluorescence, mass spectrometry, UV-vis absorbance, and NMR, respectively, in mol?

A) 10^{-18}-10^{-23}, 10^{-13}-10^{-21}, 10^{-13}-10^{-16}, 10^{-9}-10^{-11} ✔
B) 10^{-13}-10^{-21}, 10^{-18}-10^{-23}, 10^{-13}-10^{-16}, 10^{-9}-10^{-11}
C) 10^{-18}-10^{-23}, 10^{-13}-10^{-21}, 10^{-9}-10^{-11}, 10^{-13}-10^{-16}
D) 10^{-13}-10^{-21}, 10^{-13}-10^{-16}, 10^{-18}-10^{-23}, 10^{-9}-10^{-11}

30. A is a 5×5 matrix with elements $a_{ij} = a_{ji}$. Its eigenvalues are 0, ±1 and ±2. Which of the following statements best describes the properties of the matrix A?

A) A can be diagonalized by a unitary transformation.
B) A can be diagonalized by an orthogonal transformation.
C) A cannot be inverted.
D) All of the above. ✔

31. A reaction has a negative (and approximately temperature independent) enthalpy change. It does not proceed spontaneously at room temperature (25 ^{0}C). At which of the following temperatures is the reaction more likely to become spontaneous?

A) –50 ^{0}C ✔
B) 50 ^{0}C
C) 100 ^{0}C
D) 1000 ^{0}C

32.

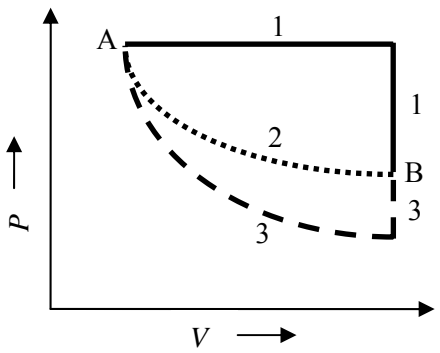

The state of 2 moles of an ideal gas is changed from the point A to the point B along three different paths, as shown in the following P-V diagram. If the change of entropy of the gas in changing its state from state A to B along the path i is denoted ΔS_i, then which of the following statements is correct?

A) $\Delta S_1 > \Delta S_2 > \Delta S_3$
B) $\Delta S_1 < \Delta S_2 < \Delta S_3$
C) $\Delta S_1 \neq \Delta S_2 \neq \Delta S_3$
D) $\Delta S_1 = \Delta S_2 = \Delta S_3$ ✔

33. Which of the following molecular species are expected to be paramagnetic? O_2^+, O_2^- and O_2^{2-} ?

A) All of them
B) Only O_2^+ and O_2^- ✔
C) Only O_2^+ and O_2^{2-}
D) Only O_2^- and O_2^{2-}

34. The reaction of sodium ethoxide with ethyliodide to form diethyl ether is termed

A) electrophilic substitution
B) nucleophilic substitution ✔
C) electrophilic addition
D) radical substitution

35. Point of group of 1,2-propadiene is

A) C_{2h}
B) C_{2v}
C) D_{2h}
D) D_{2d} ✔

36. The ^1H NMR spectrum of a compound with molecular formula C_3H_7NO shows the following features:

Chemical shift (ppm)	6.50	2.25	1.10
Shape	broad singlet	quartet	triplet

Which of the following is in agreement with this information?

A) $(CH_3)_2C{=}NOH$
B) $CH_3COCH_2NH_2$
C) $CH_3CH_2CONH_2$ ✔
D) $HCON(CH_3)_2$

37. Electrospray ionization mass spectroscopy produces multiply charged ions of proteins. On application of this technique to hemeprotein it gave a large number of peaks corresponding to different charge-states of the protein. The three consecutive peaks are observed at the m/z values:

2061, 1767, 1546

The approximate m/z value of the consecutive fourth peak in the series would be:

A) 1252
B) 1374 ✔
C) 1498
D) 1325

38. The cell potential for the following electrochemical system at 25 ^{0}C is:

$$Al(s) \mid Al^{3+} (0.01\ M) \parallel Fe^{2+} (0.1\ M) \mid Fe(s)$$

A) 1.23 V ✔
B) 1.21 V
C) 1.22 V
D) –2.10 V

39. Real gases behave differently from ideal gases because:
(i) the molecules of real gases are in constant motion.
(ii) molecules of real gases collide with the walls of the container.
(iii) molecules of real gases have volume.
(iv) molecules of real gases attract each other.

A) i and ii
B) iii only
C) iii and iv ✔
D) all of the above

40. Global warming is due to increase of

A) Methane in atmosphere
B) CO_2 in atmosphere
C) Water vapour
D) Methane and CO_2 ✔

<u>The following question does NOT carry any marks and is given to collect information only:</u>

41. How much time did you take to complete this chemistry exam?

A) Less than 1 hour.
B) Between 1 to 2 hours.
C) Between 2 to 3 hours.
D) Insufficient time was given.