Practice Set 1

A Whole Content Based Test for Class 3rd Science Asiad

1.

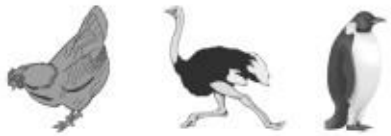

Look at the pictures of following birds.

A B C

Which statement is true about all the birds?

(a) They have webbed feet
(b) They are flightless bird
(c) They can swim and fly
(d) They have feathers covering their bodies

2.

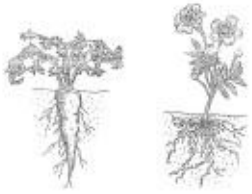

A carrot plant differs from a marigold plant because it

Carrot plant Marigold

(a) has fibrous roots
(b) has tap roots
(c) does not store food in its roots
(d) can only absorb water but not minerals

3. Which one of the following statements is correct?

(a) The leaf absorbs water and minerals for the plant
(b) The leaf helps to hold the plant firmly to the ground
(c) The leaf is where the exchange of gases happens for the plant
(d) The roots help to hold the plant upright

4.

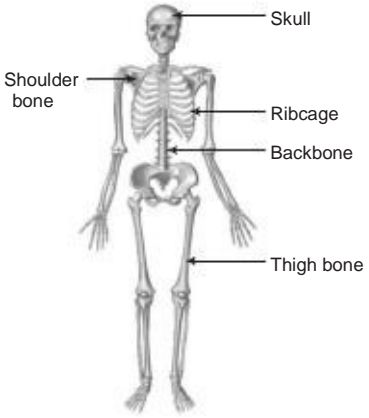

Study the human skeletal system shown in figure.

Which of the following correctly matches the organ to the part of the skeletal system protecting it?

	Brain is protected by	Heart is protected by
(a)	Skull	Backbone
(b)	Head	Thigh bone
(c)	Skull	Ribcage
(d)	Head	Shoulder bone

5.

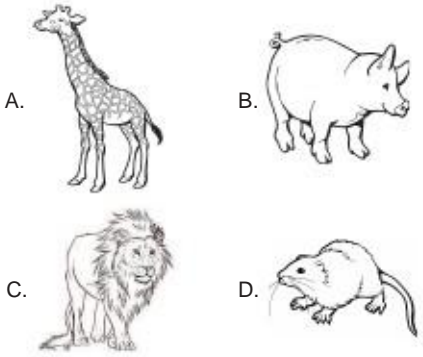

Which of the following animals feed on both plants and animals?

(a) A and B (b) B and D
(c) C and D (d) A, B and D

6. Read the clues and fill the correct word.

I. The change of water into water vapour …… .

II. The change of water vapour into water …… .

	I	II
(a)	Cooling	Boiling
(b)	Freezing	Heating
(c)	Evaporation	Condensation
(d)	Condensation	Evaporation

7. Write the time taken for one.

I. Rotation of the Earth on its axis…… .

II. Revolution of the Earth around the Sun …… .

III. Rotation of the Moon around the Earth …… .

(a) 24 hours, 365 days, 28 days
(b) 28 days, 24 hours, 65 days
(c) 365 days, 24 hours, 28 days
(d) 24 hours, 28 days, 365 days

8. Choose the incorrect statement.
(a) We should wash the fruits and vegetables well before we eat them
(b) We should throw the waste/stale food around
(c) We should eat our food at regular intervals
(d) We should always eat freshly cooked food

9. Look at the picture below of different seasons.

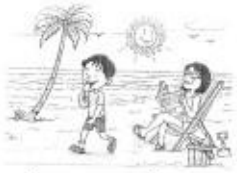

Summer

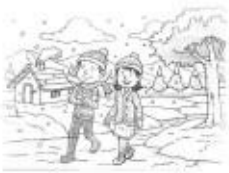

Winter

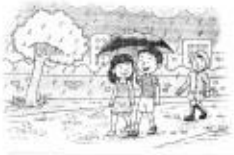

Monsoon

What cause changes in season?
(a) Rotation of the Earth on its own axis
(b) Revolution of Moon around the Sun
(c) Revolution of the Earth around the Sun
(d) Revolution of Sun around the Moon

10.

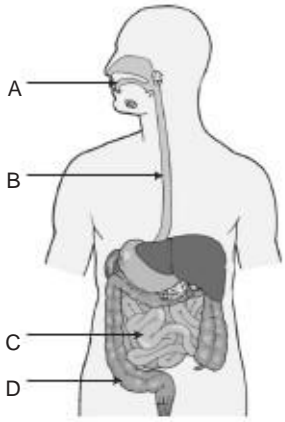

In the system shown below, digestion does not take place in the organ labelled …… .

(a) A
(b) B
(c) C
(d) D

11. Match the traffic signs with their meanings.

A.	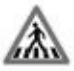	1.	No stopping
B.	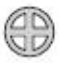	2.	Railway crossing
C.	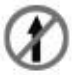	3.	Zebra crossing
D.	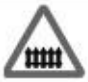	4.	No entry

	A B	C D
(a)	2 3	4 2
(c)	3 4	1 2

	A	B C D
(b)	3	1 4 2
(d)	2	4 1 3

12. Guess my name.

I am a group of stars that can be seen only in night sky. When seen in the night sky, I look like a great bear. Who am I?

(a) Star
(b) Milky way galaxy
(c) Comet
(d) Constellation

13. Which of the following statements is correct? Choose the right option.

Statement I Hand span and cubit are standard unit for measuring length of different objects.

Statement II Kilogram is the unit used for measuring mass.

(a) Statement I is correct and Statement II is incorrect
(b) Statement II is correct and Statement I is incorrect
(c) Both the statements are correct
(d) Both the statements are incorrect

14. Heart is a part of
(a) muscular system
(b) nervous system
(c) excretory system
(d) circulatory system

15. Match the following columns.

Column I	Column II
A. Multi-storeyed building	1. Winter season
B. Woollen clothes	2. A house on wheels
C. Caravan	3. House made on long pieces of wood
D. Stilt	4. Many floors

	A B C D
(a)	4 1 3 2
(c)	4 1 2 3

	A	B C D
(b)	1	2 4 3
(d)	3	4 2 1