Practice Set 1

A Test Based on Whole Content

1.

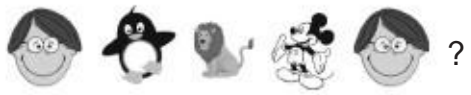

Identify the figure which will complete the given figure series.

(a) 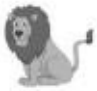
(b) 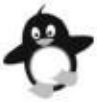
(c) 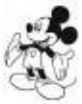
(d) 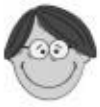

2. Three out of four figures form a group. Identify the figure that does not fit into the group.

(a) 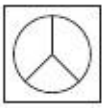
(b) 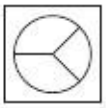
(c) 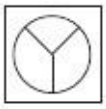
(d) 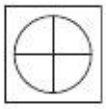

3.

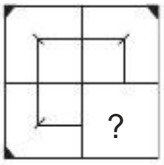

Which of the following figures will complete the figure (X)?

(X)

(a) 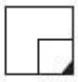
(b) 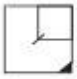
(c) 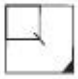
(d) 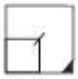

4.

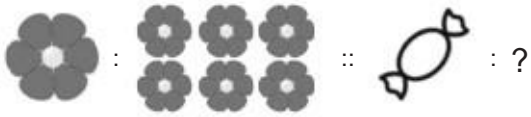

Which pattern completes the second pair in the same way as first pair?

(a) 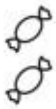
(b) 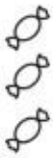
(c) 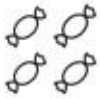
(d) 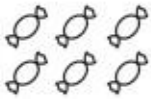

5. Choose the figure which is different from others.

(a) 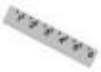
(b) 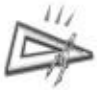
(c) 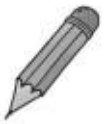
(d) 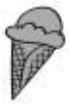

6.

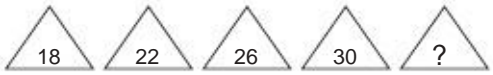

What comes next in the following series?

(a) 34 (b) 38
(c) 28 (d) 40

7.

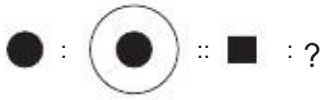

Complete the second pair in the same way as first pair.

(a) 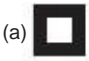
(b) 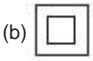
(c) 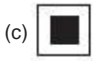
(d) 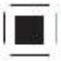

8.

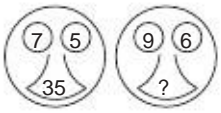

Find the missing number.

(a) 14
(b) 54
(c) 90
(d) 60

9.

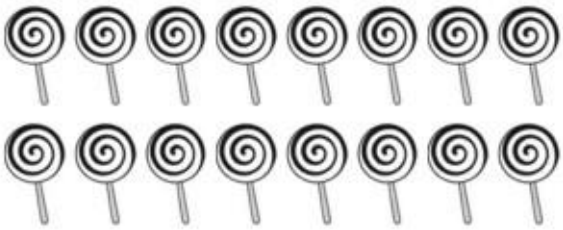

How many groups of 4 candies can be formed from given candies?

(a) 6
(b) 2
(c) 4
(d) 8

10.

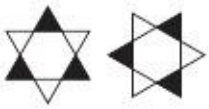

Which shape or pattern belongs to the group of shapes given?

(a) 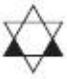
(b) 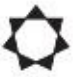
(c) 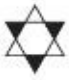
(d) 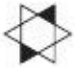

11.

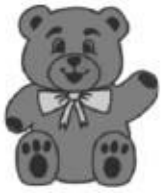

Which of the following figure is hidden in the given figure(X)?

(x)

(a) 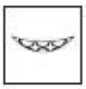
(b) 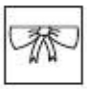
(c) 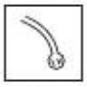
(d) 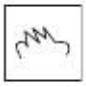

12. If Red is called Blue , Blue is called White and White is called Pink, then what is the colour of milk?

(a) Pink
(b) Red
(c) Blue
(d) White

13.

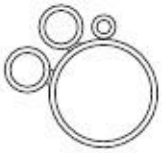

Count the number of circles in the given figure.

(a) 4
(b) 12
(c) 8
(d) 10

14.

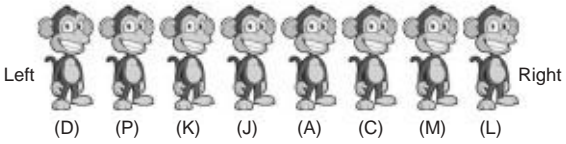

Observe the given figure carefully and answer the question given below.

Which monkey is sixth from the right end?

(a) K
(b) D
(c) A
(d) J

15. If 970 is coded as 079 , then find the code of 816 ?

(a) 861
(b) 168
(c) 186
(d) 618